Adding Within 5

Name:

**Solve each problem.**

**1)** 4 + 0 = ____

**2)** 5 + 0 = ____

**3)** 4 + 1 = ____

**4)** 2 + 2 = ____

**5)** 1 + 2 = ____

**6)** 3 + 1 = ____

**7)** 1 + 0 = ____

**8)** 1 + 1 = ____

**9)** 3 - 2 = ____

**10)** 4 - 1 = ____

**11)** 5 - 5 = ____

**12)** 2 - 1 = ____

**13)** 5 - 4 = ____

**14)** 5 - 1 = ____

**15)** 4 - 3 = ____

**16)** 4 - 4 = ____

**Answers**

1. _____
2. _____
3. _____
4. _____
5. _____
6. _____
7. _____
8. _____
9. _____
10. _____
11. _____
12. _____
13. _____
14. _____
15. _____
16. _____



| | | | | | | | | | | |
|---|---|---|---|---|---|---|---|---|---|---|
| 1-10 | 94 | 88 | 81 | 75 | 69 | 63 | 56 | 50 | 44 | 38 |
| 11-16 | 31 | 25 | 19 | 13 | 6 | 0 | | | | |

Adding Within 5

Name: **Answer Key**

**Solve each problem.**

**1)** 4 + 0 = 4

**2)** 5 + 0 = 5

**3)** 4 + 1 = 5

**4)** 2 + 2 = 4

**5)** 1 + 2 = 3

**6)** 3 + 1 = 4

**7)** 1 + 0 = 1

**8)** 1 + 1 = 2

**9)** 3 - 2 = 1

**10)** 4 - 1 = 3

**11)** 5 - 5 = 0

**12)** 2 - 1 = 1

**13)** 5 - 4 = 1

**14)** 5 - 1 = 4

**15)** 4 - 3 = 1

**16)** 4 - 4 = 0

**Answers**

1. 4
2. 5
3. 5
4. 4
5. 3
6. 4
7. 1
8. 2
9. 1
10. 3
11. 0
12. 1
13. 1
14. 4
15. 1
16. 0



| | | | | | | | | | | |
|---|---|---|---|---|---|---|---|---|---|---|
| 1-10 | 94 | 88 | 81 | 75 | 69 | 63 | 56 | 50 | 44 | 38 |
| 11-16 | 31 | 25 | 19 | 13 | 6 | 0 | | | | |

Adding Within 5

Name:

**Solve each problem.**

1) 4 + 0 = ____

2) 5 + 0 = ____

3) 4 + 1 = ____

4) 2 + 2 = ____

5) 1 + 2 = ____

6) 3 + 1 = ____

7) 1 + 0 = ____

8) 1 + 1 = ____

9) 3 - 2 = ____

10) 4 - 1 = ____

11) 5 - 5 = ____

12) 2 - 1 = ____

13) 5 - 4 = ____

14) 5 - 1 = ____

15) 4 - 3 = ____

16) 4 - 4 = ____

**Answers**

1. ____
2. ____
3. ____
4. ____
5. ____
6. ____
7. ____
8. ____
9. ____
10. ____
11. ____
12. ____
13. ____
14. ____
15. ____
16. ____



| | | | | | | | | | | |
|---|---|---|---|---|---|---|---|---|---|---|
| 1-10 | 94 | 88 | 81 | 75 | 69 | 63 | 56 | 50 | 44 | 38 |
| 11-16 | 31 | 25 | 19 | 13 | 6 | 0 | | | | |