Finding the Area of Right Triangles with a Grid

Name:

Find the area of each triangle in blocks (b).

The area of a **right** triangle is half the area of the rectangle that would surround it.

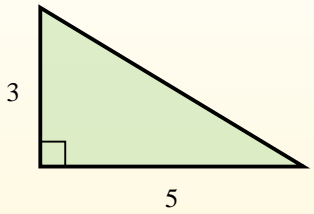

In this example, the surrounding rectangle would have an area of 15 blocks (15 b^2).

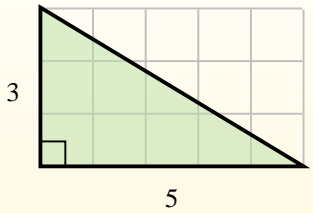

Half of 15 is 7.5
This **right** triangle has an area of 7.5 b^2.

1)

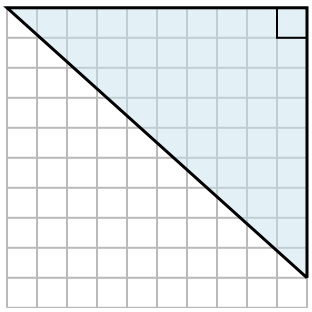

2)

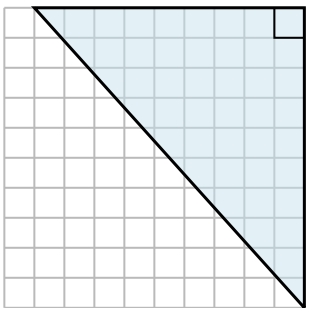

3)

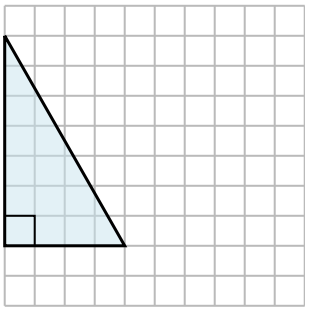

4)

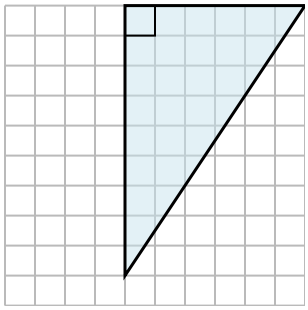

5)

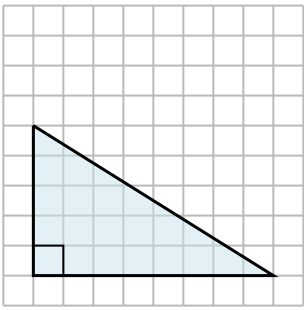

6)

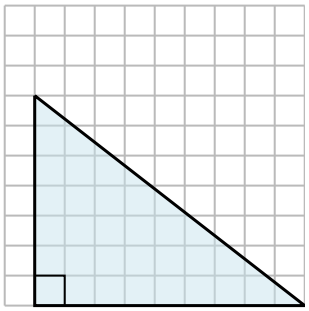

7)

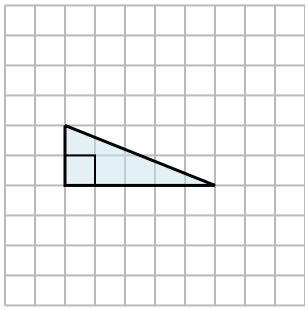

8)

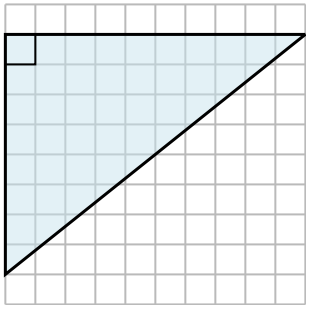

9)

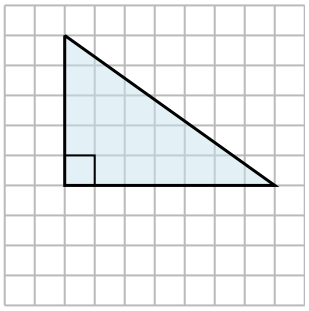

Answers

1. _____
2. _____
3. _____
4. _____
5. _____
6. _____
7. _____
8. _____
9. _____

1-9	89	78	67	56	44	33	22	11	0

Finding the Area of Right Triangles with a Grid Name: **Answer Key**

Find the area of each triangle in blocks (b).

The area of a **right** triangle is half the area of the rectangle that would surround it.

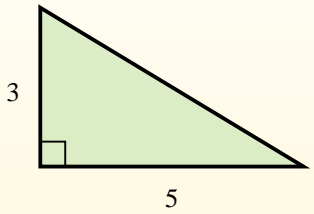

In this example, the surrounding rectangle would have an area of 15 blocks (15 b^2).

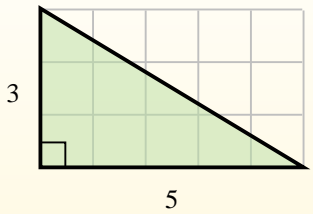

Half of 15 is 7.5
This **right** triangle has an area of 7.5 b^2.

1)

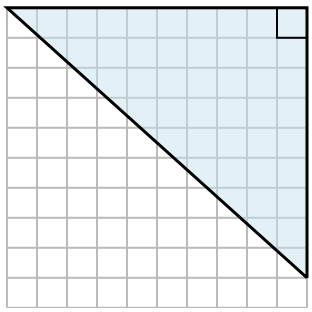

2)

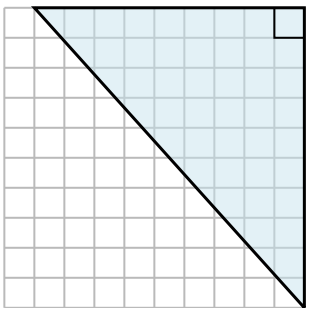

3)

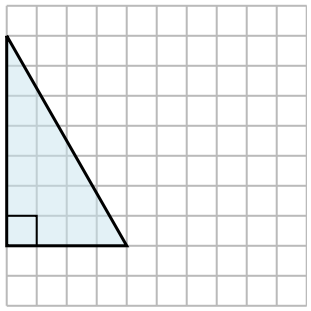

4)

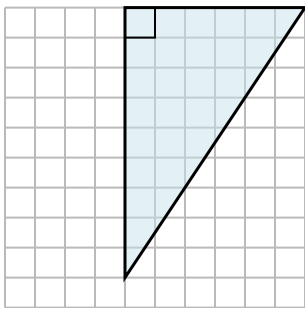

5)

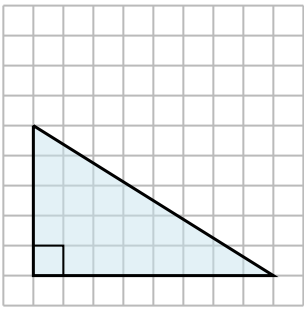

6)

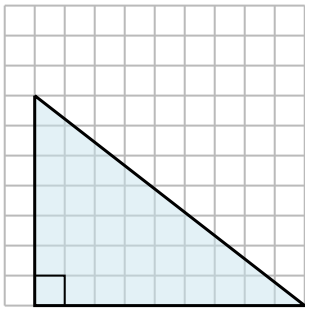

7)

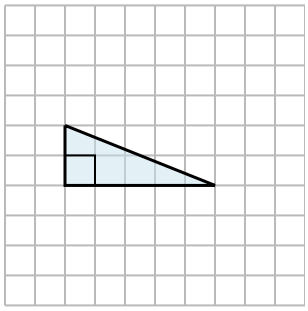

8)

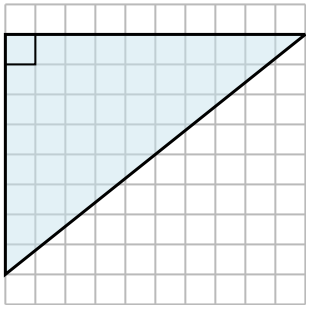

9)

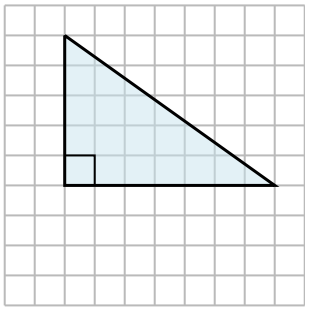

Answers

1. 45 b^2
2. 45 b^2
3. 14 b^2
4. 27 b^2
5. 20 b^2
6. 31.5 b^2
7. 5 b^2
8. 40 b^2
9. 17.5 b^2