Finding Equivalent Fractions with a NumberLine

Name:

Use the number lines to answer the questions.

1)

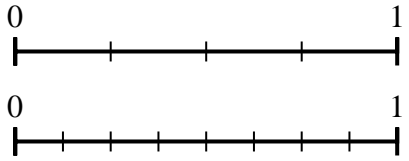

Using the number lines shown, what is the equivalent fraction to $^{2}/_{4}$?

2)

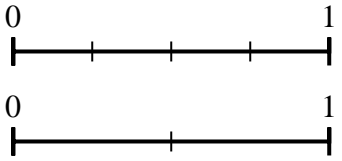

Using the number lines shown, what is the equivalent fraction to $^{4}/_{4}$?

3)

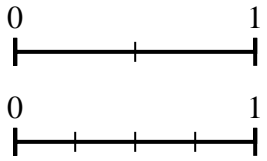

Using the number lines shown, what is the equivalent fraction to $^{1}/_{2}$?

4)

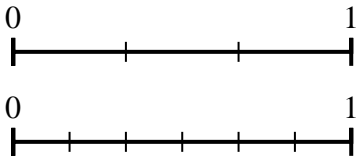

Using the number lines shown, what is the equivalent fraction to $^{2}/_{3}$?

5)

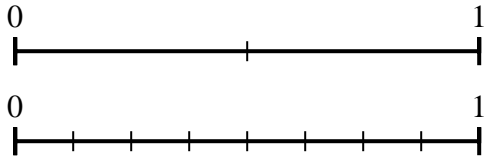

Using the number lines shown, what is the equivalent fraction to $^{1}/_{2}$?

6)

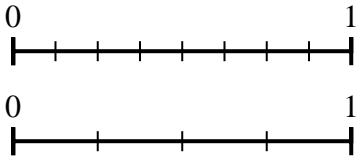

Using the number lines shown, what is the equivalent fraction to $^{2}/_{8}$?

7)

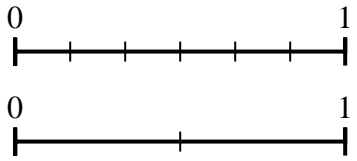

Using the number lines shown, what is the equivalent fraction to $^{0}/_{6}$?

8)

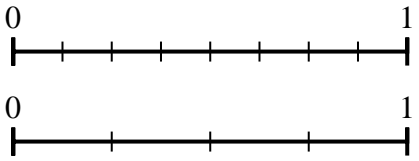

Using the number lines shown, what is the equivalent fraction to $^{6}/_{8}$?

Answers

1. _____
2. _____
3. _____
4. _____
5. _____
6. _____
7. _____
8. _____

1-8	88	75	63	50	38	25	13	0

Finding Equivalent Fractions with a NumberLine Name: **Answer Key**

Use the number lines to answer the questions.

1)

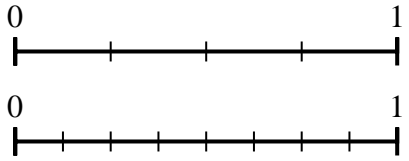

Using the number lines shown, what is the equivalent fraction to $^{2}/_{4}$?

2)

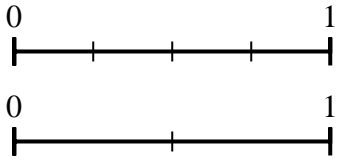

Using the number lines shown, what is the equivalent fraction to $^{4}/_{4}$?

3)

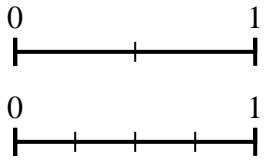

Using the number lines shown, what is the equivalent fraction to $^{1}/_{2}$?

4)

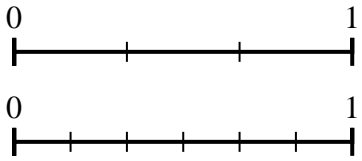

Using the number lines shown, what is the equivalent fraction to $^{2}/_{3}$?

5)

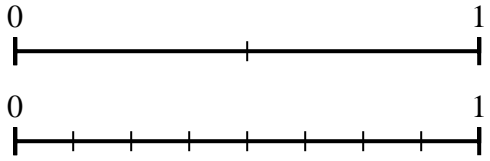

Using the number lines shown, what is the equivalent fraction to $^{1}/_{2}$?

6)

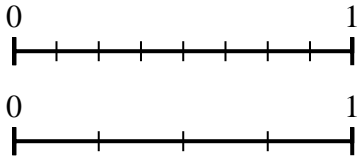

Using the number lines shown, what is the equivalent fraction to $^{2}/_{8}$?

7)

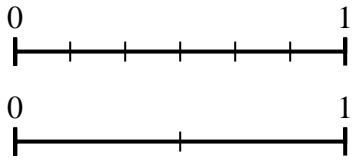

Using the number lines shown, what is the equivalent fraction to $^{0}/_{6}$?

8)

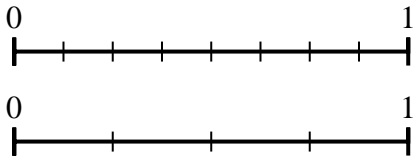

Using the number lines shown, what is the equivalent fraction to $^{6}/_{8}$?

Answers

1. $^{4}/_{8}$
2. $^{2}/_{2}$
3. $^{2}/_{4}$
4. $^{4}/_{6}$
5. $^{4}/_{8}$
6. $^{1}/_{4}$
7. $^{0}/_{2}$
8. $^{3}/_{4}$

1-8	88	75	63	50	38	25	13	0