Dividing with a Numberline

Name:

Use the numberline to solve each problem. The first is marked for you.

1)

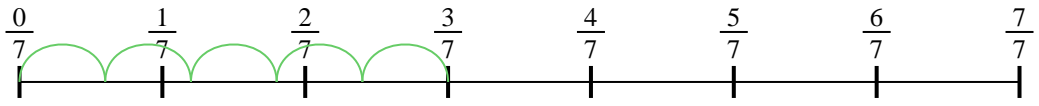

$\frac{3}{7} \div 5$

2)

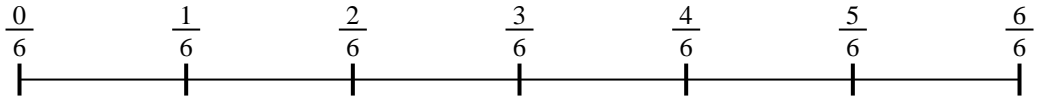

$\frac{2}{6} \div 3$

3)

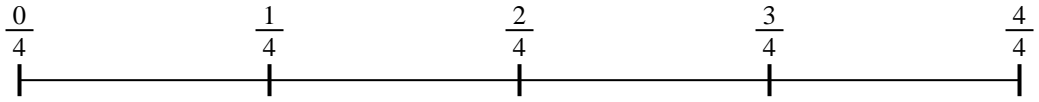

$\frac{2}{4} \div 4$

4)

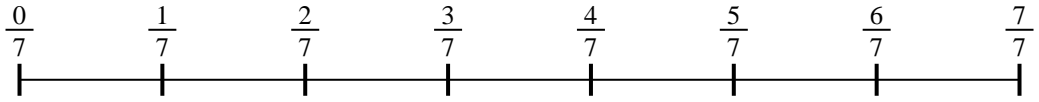

$\frac{2}{7} \div 5$

5)

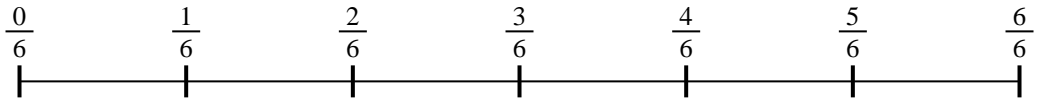

$\frac{4}{6} \div 5$

6)

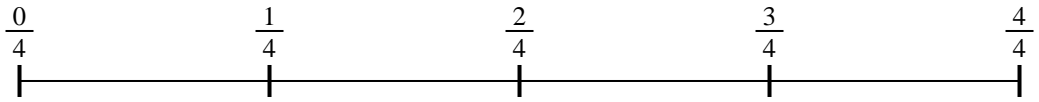

$\frac{2}{4} \div 6$

7)

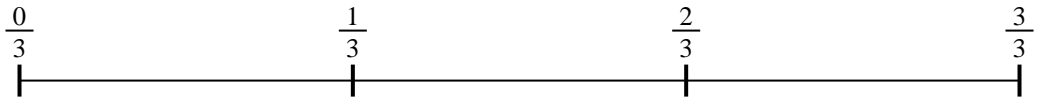

$\frac{2}{3} \div 2$

8)

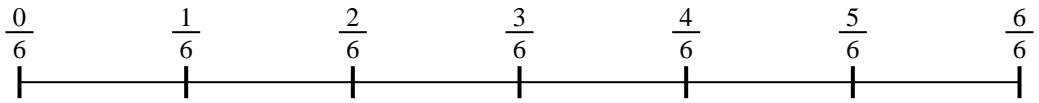

$\frac{5}{6} \div 6$

9)

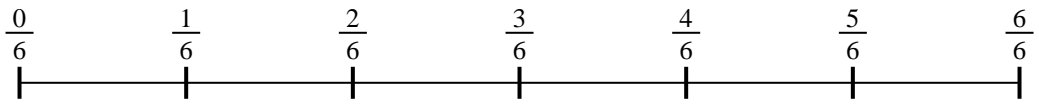

$\frac{4}{6} \div 6$

Answers

1. _____
2. _____
3. _____
4. _____
5. _____
6. _____
7. _____
8. _____
9. _____

1-9	89	78	67	56	44	33	22	11	0

Dividing with a Numberline

Name: **Answer Key**

Use the numberline to solve each problem. The first is marked for you.

1)

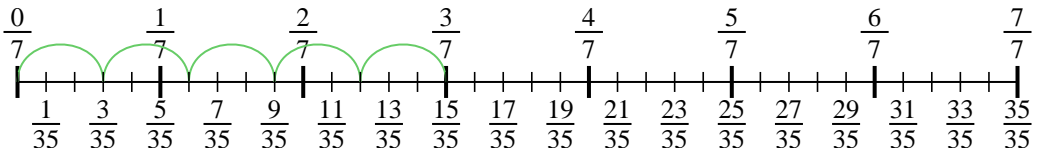

$\frac{3}{7} \div 5$

2)

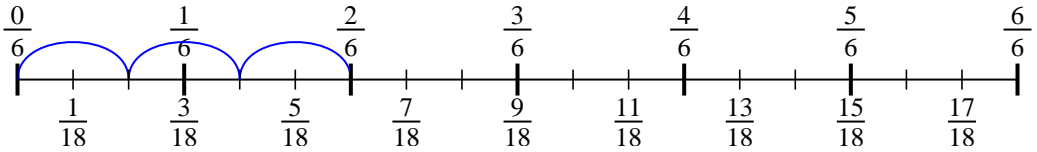

$\frac{2}{6} \div 3$

3)

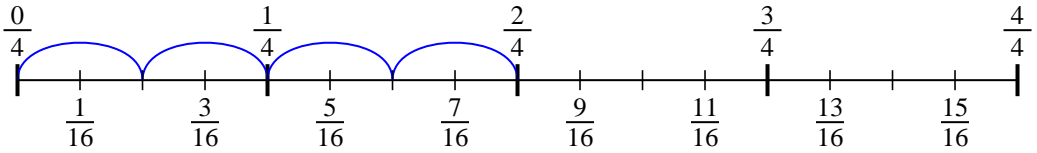

$\frac{2}{4} \div 4$

4)

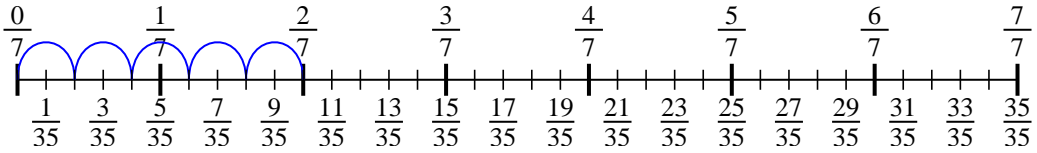

$\frac{2}{7} \div 5$

5)

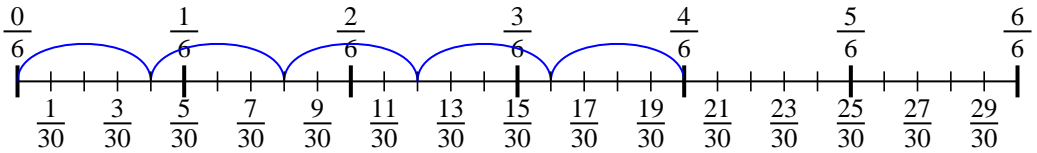

$\frac{4}{6} \div 5$

6)

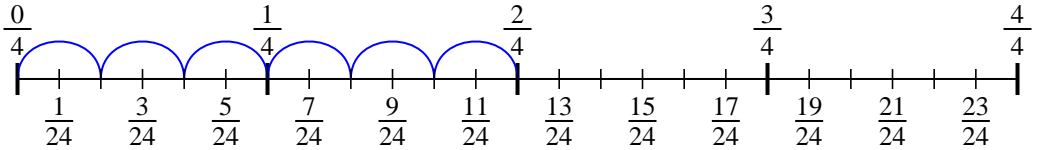

$\frac{2}{4} \div 6$

7)

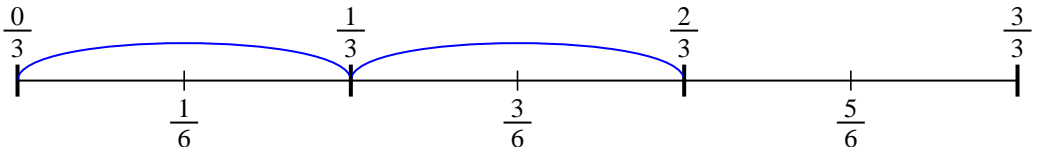

$\frac{2}{3} \div 2$

8)

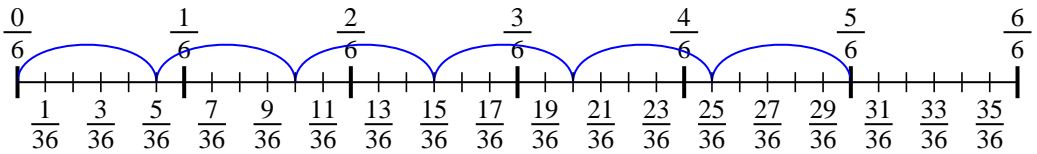

$\frac{5}{6} \div 6$

9)

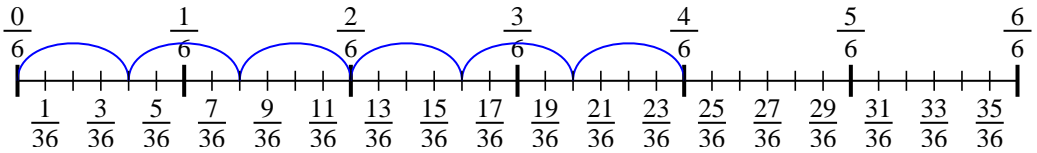

$\frac{4}{6} \div 6$

Answers

1. $\frac{3}{35}$
2. $\frac{2}{18}$
3. $\frac{2}{16}$
4. $\frac{2}{35}$
5. $\frac{4}{30}$
6. $\frac{2}{24}$
7. $\frac{2}{6}$
8. $\frac{5}{36}$
9. $\frac{4}{36}$

1-9	89	78	67	56	44	33	22	11	0

Dividing with a Numberline

Name:

Use the numberline to solve each problem. The first is marked for you.

$^{2}/_{18}$	$^{2}/_{24}$	$^{5}/_{36}$	$^{2}/_{16}$
$^{4}/_{36}$	$^{3}/_{35}$	$^{2}/_{35}$	$^{4}/_{30}$
$^{2}/_{6}$			

1)

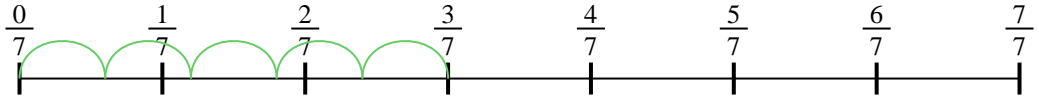

$^{3}/_{7} \div 5$

2)

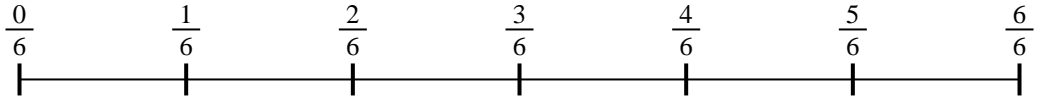

$^{2}/_{6} \div 3$

3)

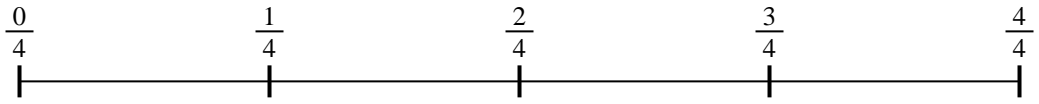

$^{2}/_{4} \div 4$

4)

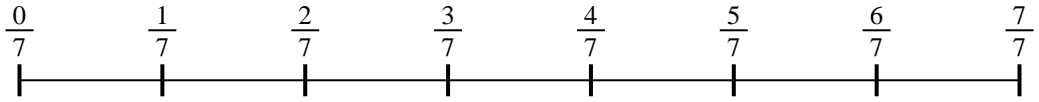

$^{2}/_{7} \div 5$

5)

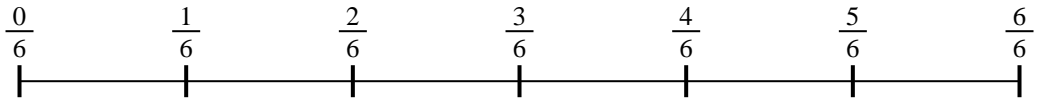

$^{4}/_{6} \div 5$

6)

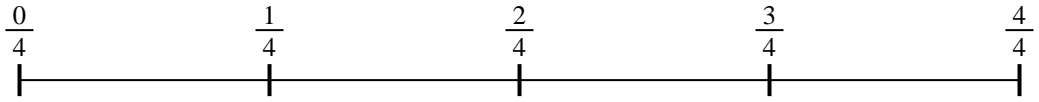

$^{2}/_{4} \div 6$

7)

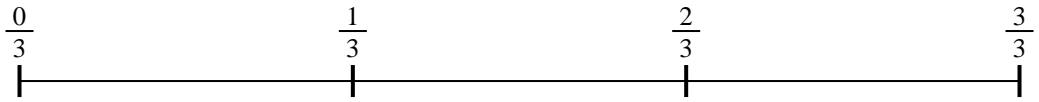

$^{2}/_{3} \div 2$

8)

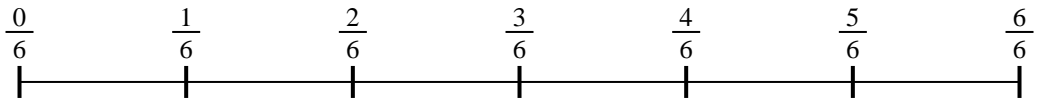

$^{5}/_{6} \div 6$

9)

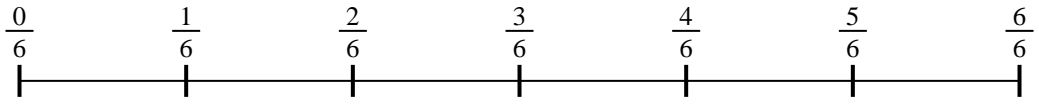

$^{4}/_{6} \div 6$

Answers

1. _____
2. _____
3. _____
4. _____
5. _____
6. _____
7. _____
8. _____
9. _____

1-9	89	78	67	56	44	33	22	11	0