Partition and label each shape.

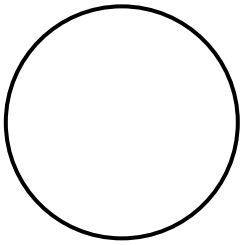

Ex) *Split the shape into 2 equal parts and label each part.*

1)

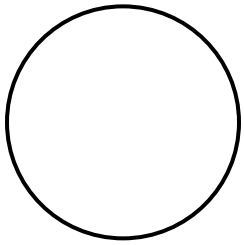

Split the shape into 4 equal parts and label each part.

2)

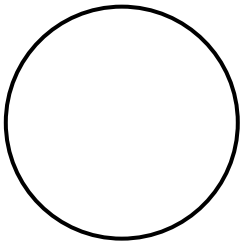

Split the shape into 8 equal parts and label each part.

3)

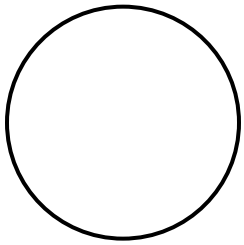

Split the shape into 3 equal parts and label each part.

4)

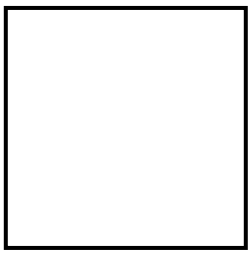

Split the shape into 6 equal parts and label each part.

5)

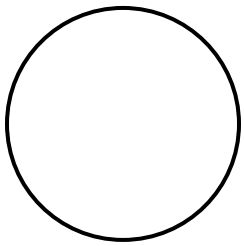

Split the shape into 4 equal parts and label each part.

6)

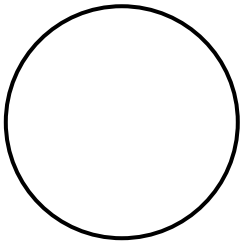

Split the shape into 6 equal parts and label each part.

7)

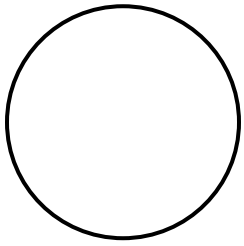

Split the shape into 2 equal parts and label each part.

8)

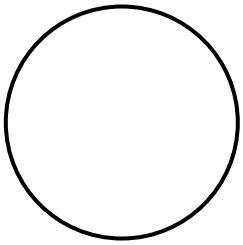

Split the shape into 8 equal parts and label each part.

9)

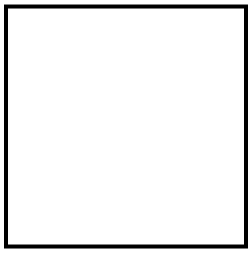

Split the shape into 3 equal parts and label each part.

Partition and label each shape.

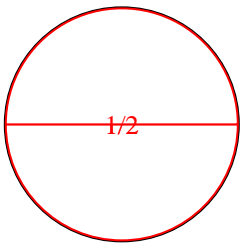

Ex) *Split the shape into 2 equal parts and label each part.*

1)

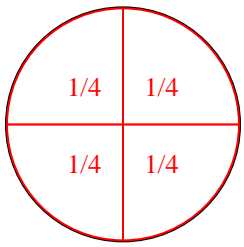

Split the shape into 4 equal parts and label each part.

2)

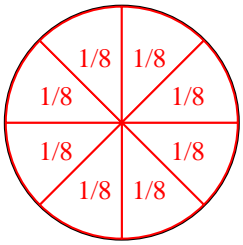

Split the shape into 8 equal parts and label each part.

3)

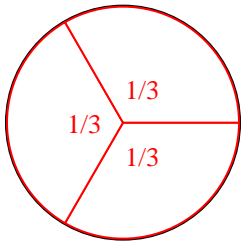

Split the shape into 3 equal parts and label each part.

4)

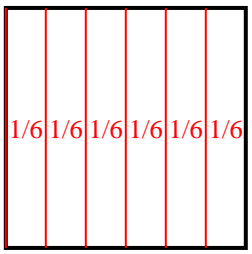

Split the shape into 6 equal parts and label each part.

5)

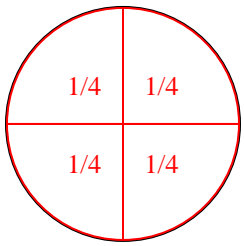

Split the shape into 4 equal parts and label each part.

6)

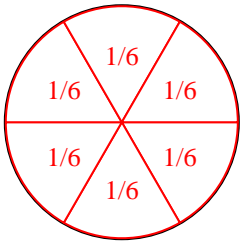

Split the shape into 6 equal parts and label each part.

7)

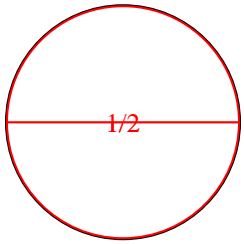

Split the shape into 2 equal parts and label each part.

8)

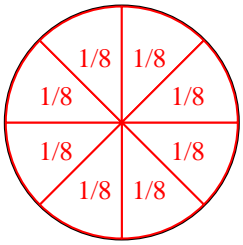

Split the shape into 8 equal parts and label each part.

9)

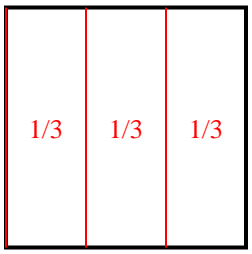

Split the shape into 3 equal parts and label each part.