Rewriting Multiplication Problems

Name:

Express each set as a multiplication problem.

Ex) 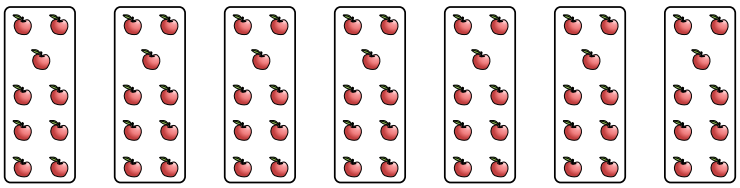

1) 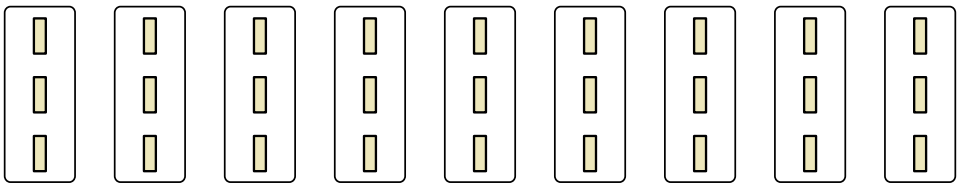

2) 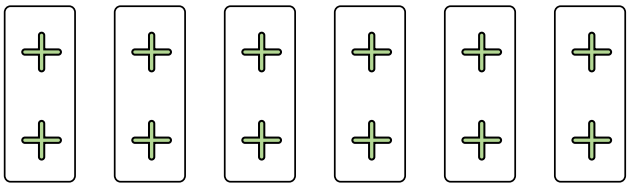

3) 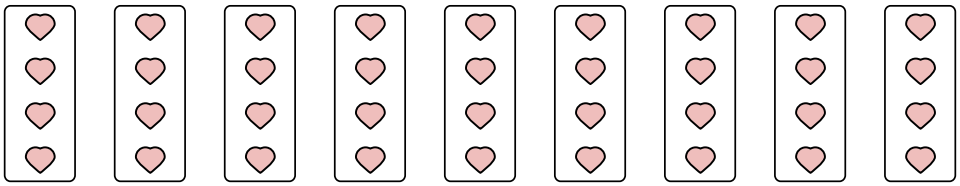

4) 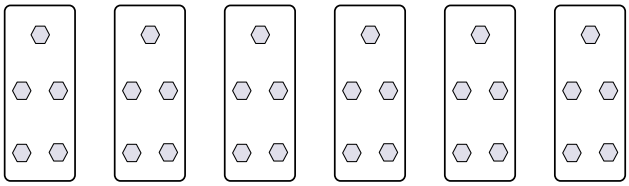

5) 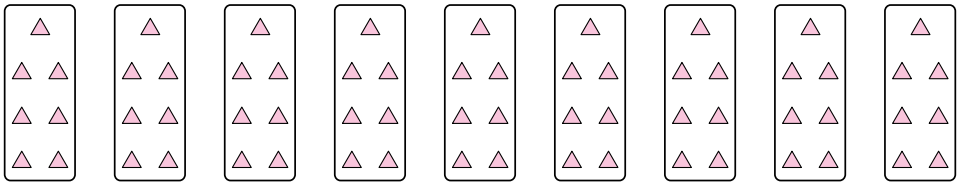

6) 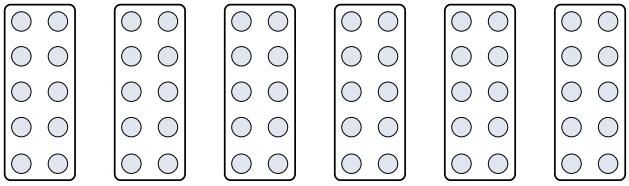

7) 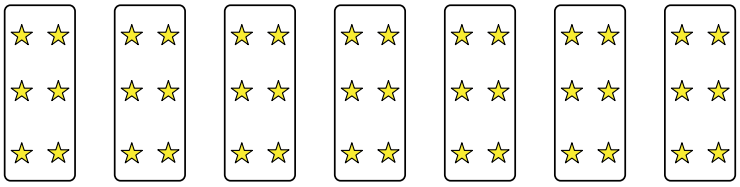

8) 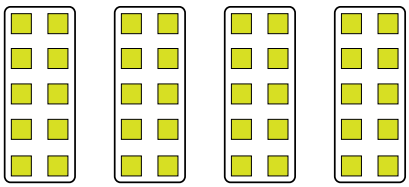

Answers

Ex. 7×9=63

1. _____

2. _____

3. _____

4. _____

5. _____

6. _____

7. _____

8. _____

1-8	88	75	63	50	38	25	13	0

Rewriting Multiplication Problems

Name: **Answer Key**

Express each set as a multiplication problem.

Ex)

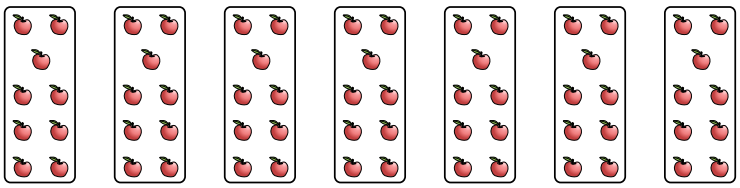

1)

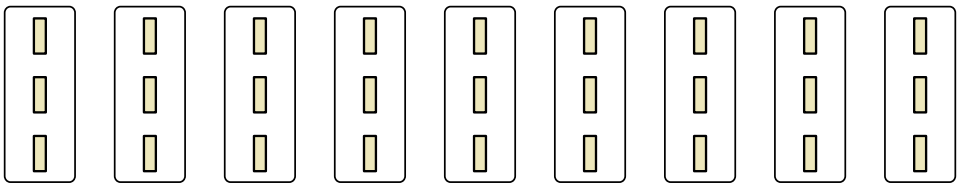

2)

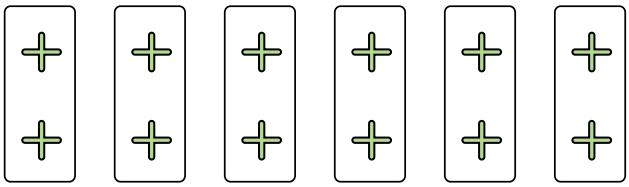

3)

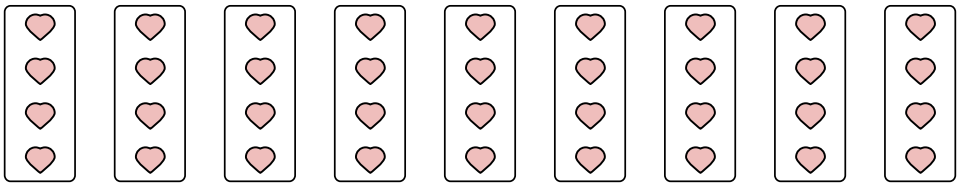

4)

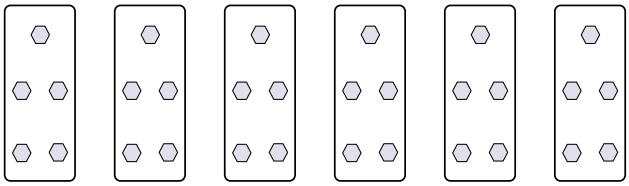

5)

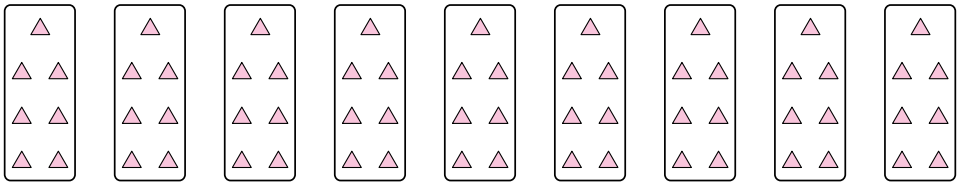

6)

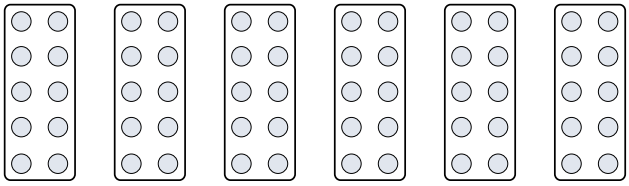

7)

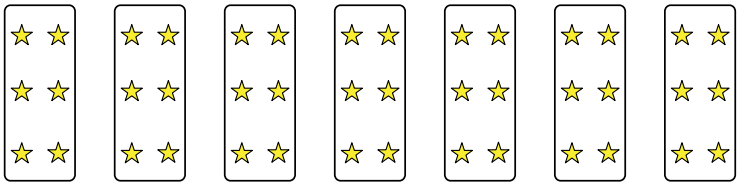

8)

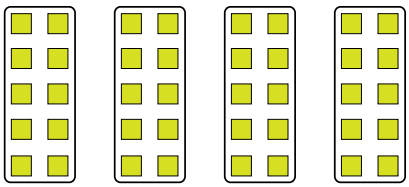

Answers

Ex. 7×9=63

1. 9×3=27
2. 6×2=12
3. 9×4=36
4. 6×5=30
5. 9×7=63
6. 6×10=60
7. 7×6=42
8. 4×10=40

1-8	88	75	63	50	38	25	13	0