Rewriting Multiplication Problems

Name:

Express each set as a multiplication problem.

Ex)

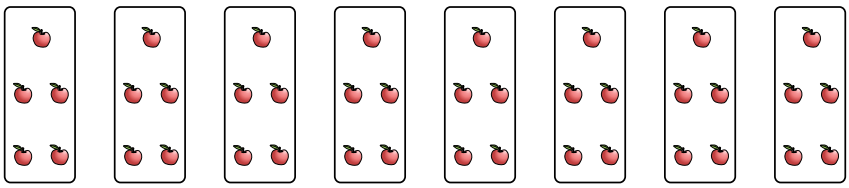

1)

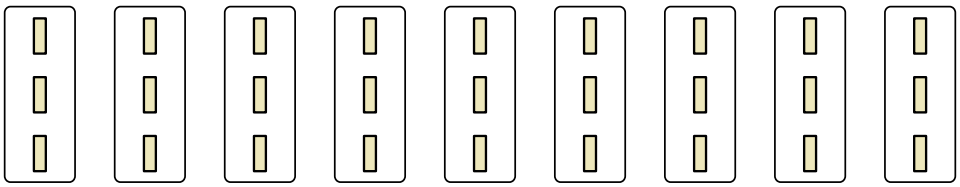

2)

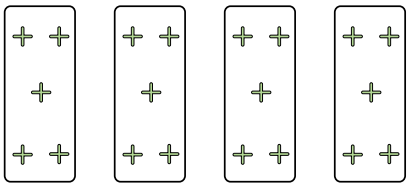

3)

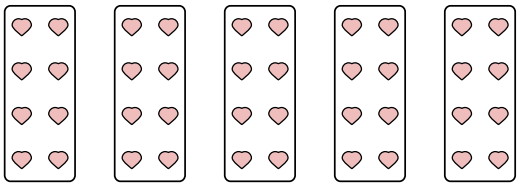

4)

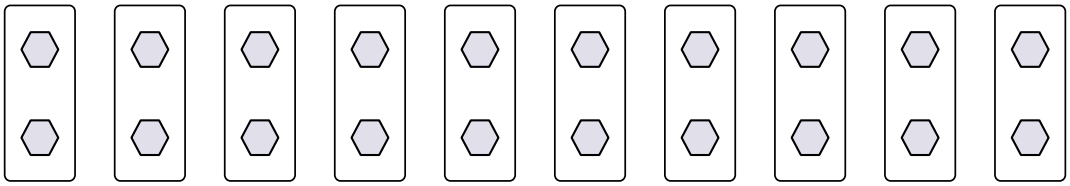

5)

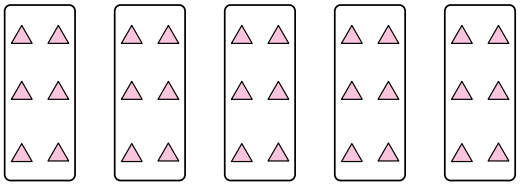

6)

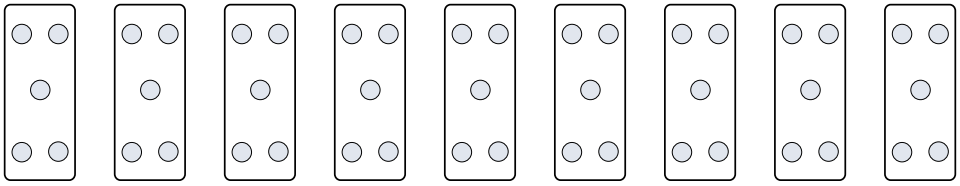

7)

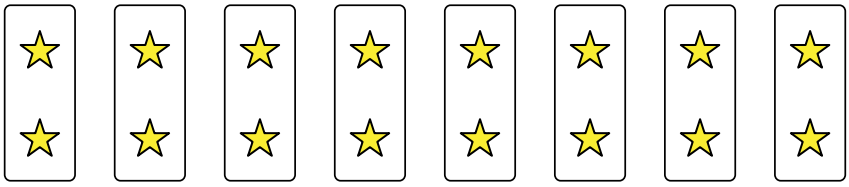

8)

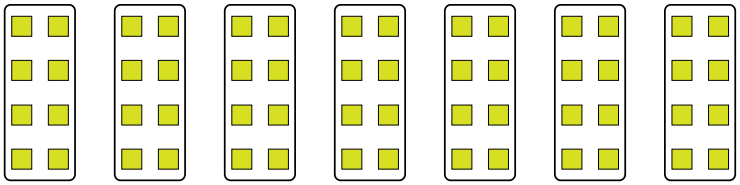

Answers

Ex. 8×5=40

1. _____
2. _____
3. _____
4. _____
5. _____
6. _____
7. _____
8. _____

1-8	88	75	63	50	38	25	13	0

Rewriting Multiplication Problems

Name: **Answer Key**

Express each set as a multiplication problem.

Ex)

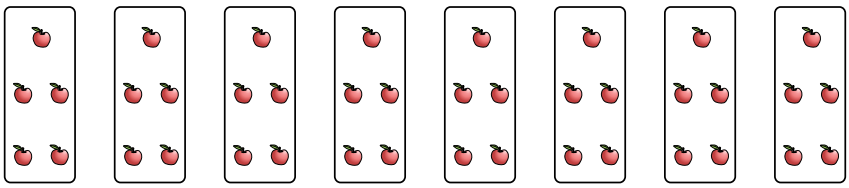

1)

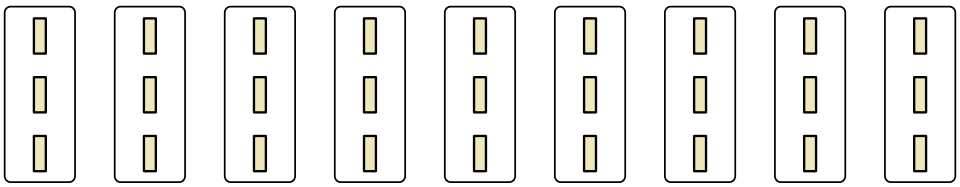

2)

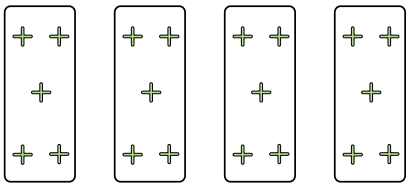

3)

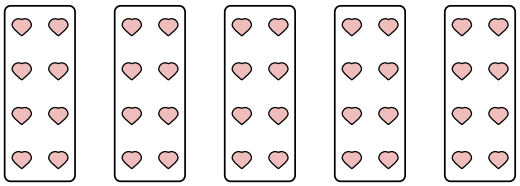

4)

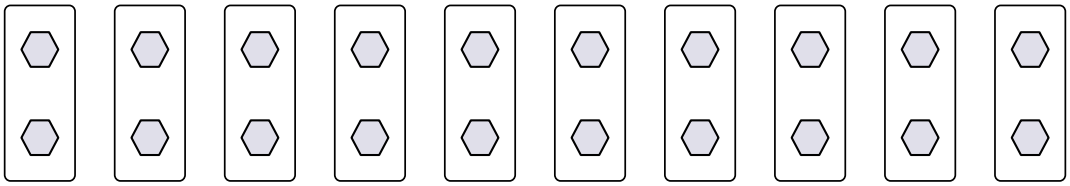

5)

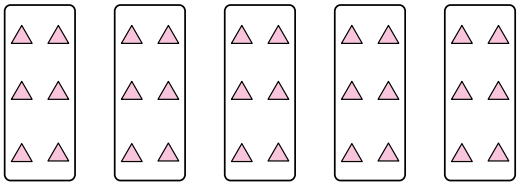

6)

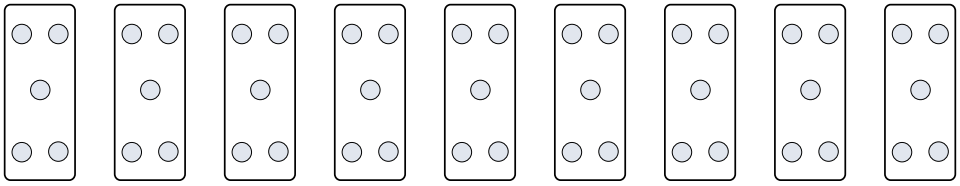

7)

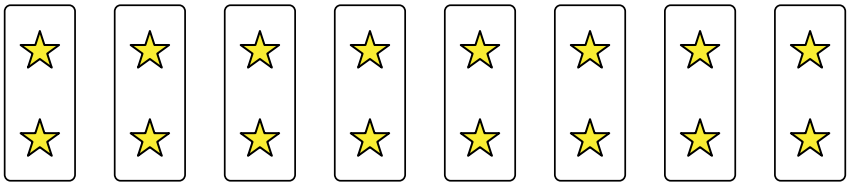

8)

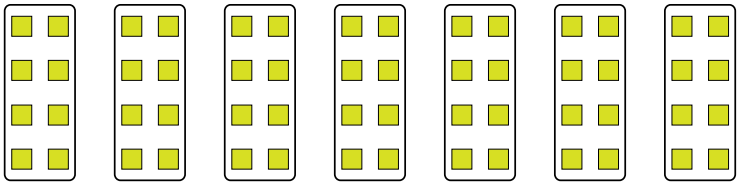

Answers

Ex. 8×5=40

1. 9×3=27

2. 4×5=20

3. 5×8=40

4. 10×2=20

5. 5×6=30

6. 9×5=45

7. 8×2=16

8. 7×8=56

1-8	88	75	63	50	38	25	13	0