Reading a Pie Graph

Name:

Use the graph to solve.

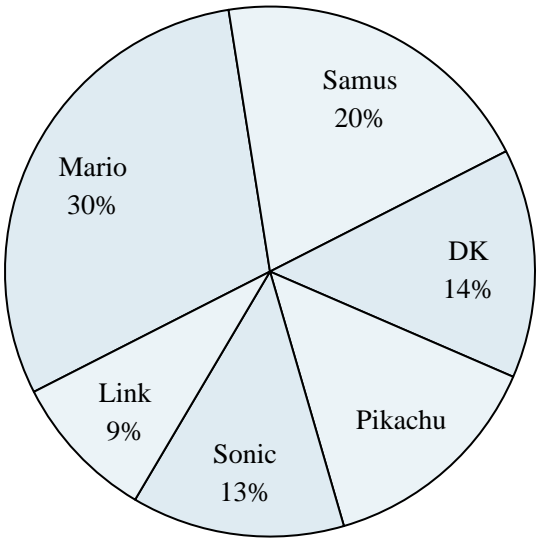

Favorite Game Character

1) Which character was the most popular?

2) Which character was the least popular?

3) What percent of people said DK was their favorite?

4) What percent of people said either Sonic or Link was their favorite?

5) Which two characters did about half the people say was their favorite?

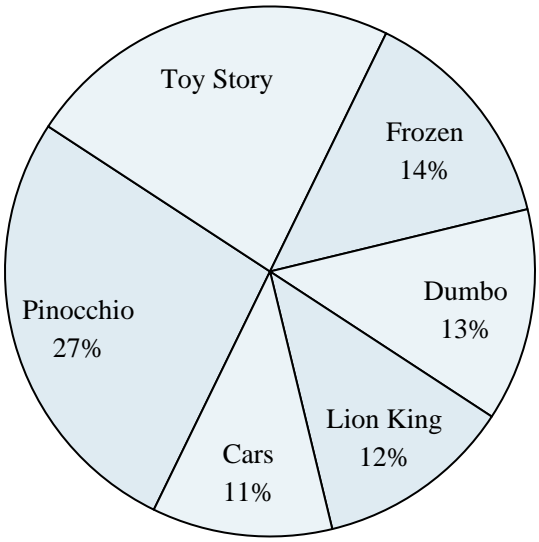

Favorite Disney Movie

6) Which movie was the most popular?

7) Which movie was the least popular?

8) Which two movies did about half the people say was their favorite?

9) What percent of people said Pinocchio was their favorite?

10) What percent of people said either Toy Story or Lion King was their favorite?

Answers

1. _____
2. _____
3. _____
4. _____
5. _____
6. _____
7. _____
8. _____
9. _____
10. _____

Reading a Pie Graph

Name: **Answer Key**

Use the graph to solve.

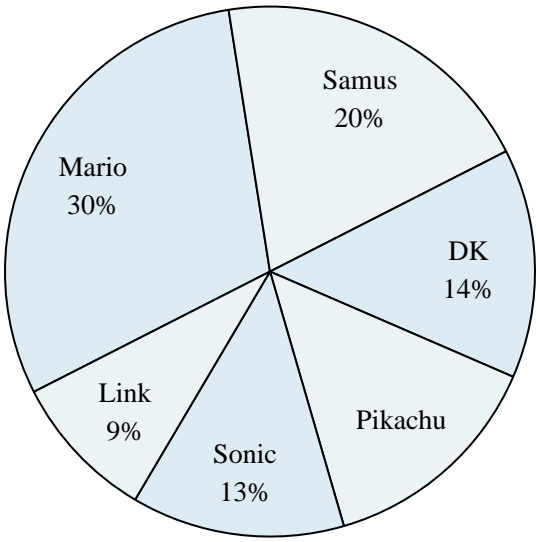

Favorite Game Character

1) Which character was the most popular?

2) Which character was the least popular?

3) What percent of people said DK was their favorite?

4) What percent of people said either Sonic or Link was their favorite?

5) Which two characters did about half the people say was their favorite?

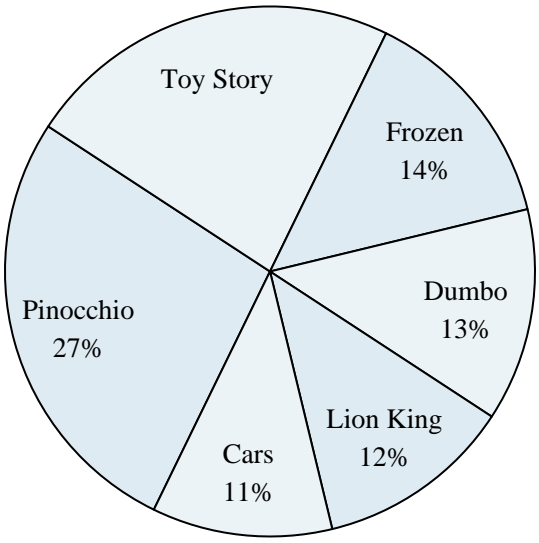

Favorite Disney Movie

6) Which movie was the most popular?

7) Which movie was the least popular?

8) Which two movies did about half the people say was their favorite?

9) What percent of people said Pinocchio was their favorite?

10) What percent of people said either Toy Story or Lion King was their favorite?

Answers

1. **Mario**
2. **Link**
3. **14%**
4. **22%**
5. **Mario & Samus**
6. **Pinocchio**
7. **Cars**
8. **Pinocchio & Toy Story**
9. **27%**
10. **35%**

1-10	90	80	70	60	50	40	30	20	10	0