Rounding to Hundred (with Numberlines) Name:

Use the numberlines to round each number to the nearest 100.

Ex) 356

1) 1,360

2) 7,216

3) 51,669

4) 670

5) 171

6) 80,458

7) 9,425

8) 616

9) 88,299

10) 5,076

Answers

Ex. 400

1. _____

2. _____

3. _____

4. _____

5. _____

6. _____

7. _____

8. _____

9. _____

10. _____

1-10	90	80	70	60	50	40	30	20	10	0

Rounding to Hundred (with Numberlines) Name: **Answer Key**

Use the numberlines to round each number to the nearest 100.

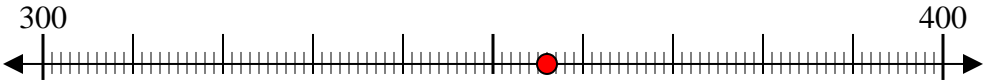

Ex) 356

1)

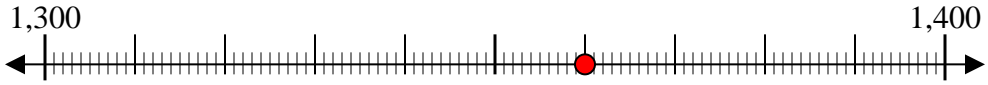

1,360

2)

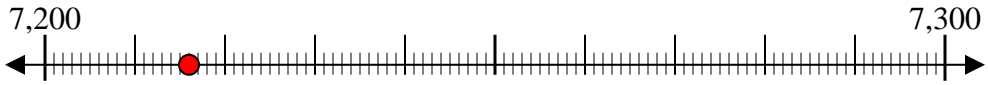

7,216

3)

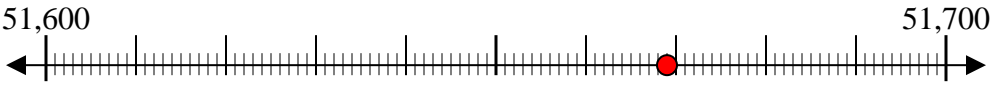

51,669

4) 670

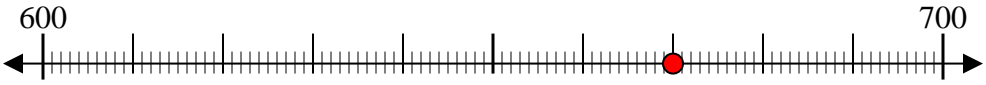

5) 171

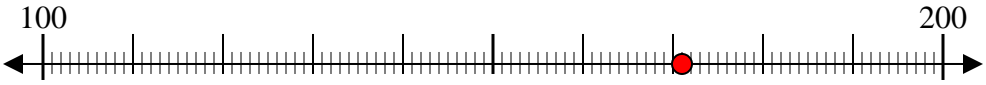

6)

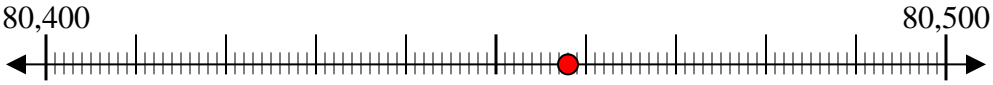

80,458

7)

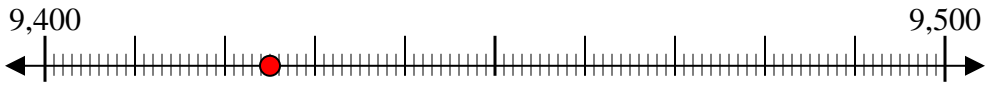

9,425

8) 616

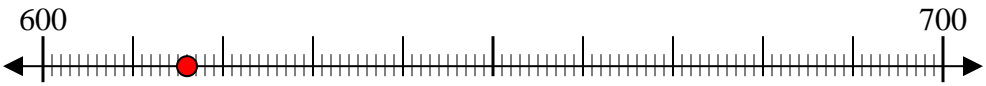

9)

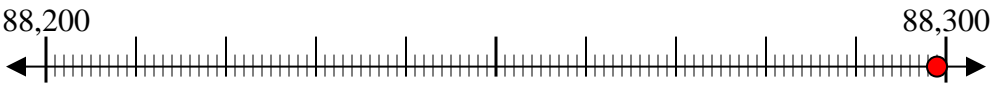

88,299

10)

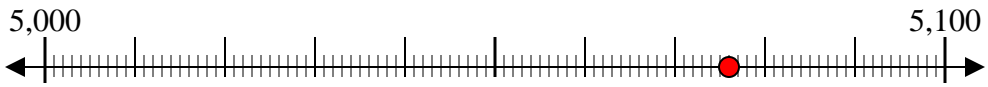

5,076

Answers

Ex.	400
1.	1,400
2.	7,200
3.	51,700
4.	700
5.	200
6.	80,500
7.	9,400
8.	600
9.	88,300
10.	5,100

1-10	90	80	70	60	50	40	30	20	10	0