Rounding with Numberlines

Name:

Mark the location (approximate) on the numberline and then solve.

1)

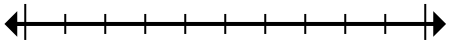

Round 992 to the nearest hundred.

2)

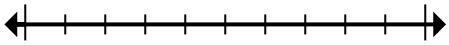

Round 629,685 to the nearest thousand.

3)

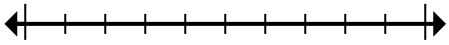

Round 1,832,595 to the nearest thousand.

4)

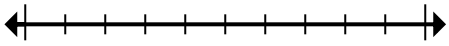

Round 122,944 to the nearest hundred thousand.

5)

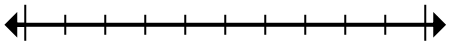

Round 24,550 to the nearest hundred.

6)

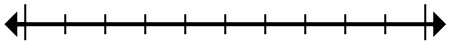

Round 407,382 to the nearest hundred thousand.

7)

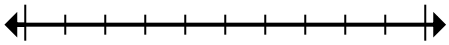

Round 37,943 to the nearest ten thousand.

8)

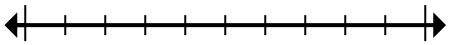

Round 4,600,065 to the nearest ten thousand.

9)

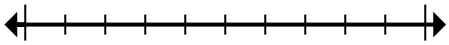

Round 75,765 to the nearest ten thousand.

10)

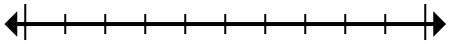

Round 8,223 to the nearest thousand.

11)

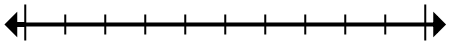

Round 104 to the nearest hundred.

12)

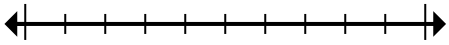

Round 108,051 to the nearest hundred.

Answers

1. _____
2. _____
3. _____
4. _____
5. _____
6. _____
7. _____
8. _____
9. _____
10. _____
11. _____
12. _____

1-10	92	83	75	67	58	50	42	33	25	17
11-12	8	0								

Rounding with Numberlines

Name: **Answer Key**

Mark the location (approximate) on the numberline and then solve.

1)

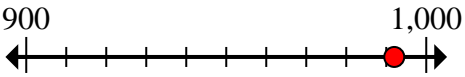

Round 992 to the nearest hundred.

2)

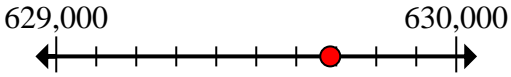

Round 629,685 to the nearest thousand.

3)

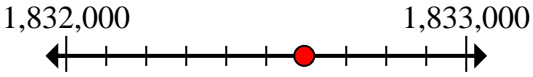

Round 1,832,595 to the nearest thousand.

4)

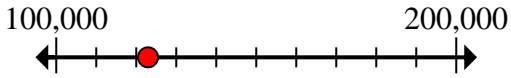

Round 122,944 to the nearest hundred thousand.

5)

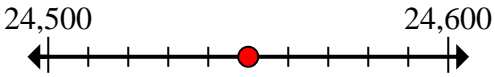

Round 24,550 to the nearest hundred.

6)

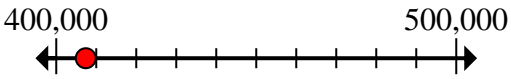

Round 407,382 to the nearest hundred thousand.

7)

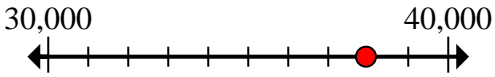

Round 37,943 to the nearest ten thousand.

8)

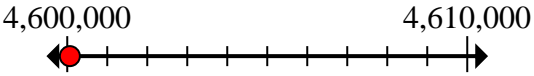

Round 4,600,065 to the nearest ten thousand.

9)

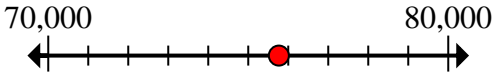

Round 75,765 to the nearest ten thousand.

10)

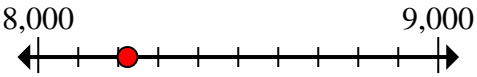

Round 8,223 to the nearest thousand.

11)

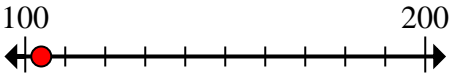

Round 104 to the nearest hundred.

12)

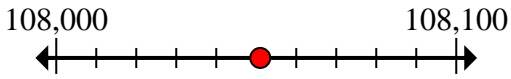

Round 108,051 to the nearest hundred.

Answers

1. **1,000**
2. **630,000**
3. **1,833,000**
4. **100,000**
5. **24,600**
6. **400,000**
7. **40,000**
8. **4,600,000**
9. **80,000**
10. **8,000**
11. **100**
12. **108,100**

1-10	92	83	75	67	58	50	42	33	25	17
11-12	8	0								

Rounding with Numberlines

Name:

Mark the location (approximate) on the numberline and then solve.

108,100	8,000	1,000	24,600
80,000	40,000	4,600,000	630,000
400,000	100	100,000	1,833,000

1)

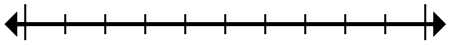

Round 992 to the nearest hundred.

2)

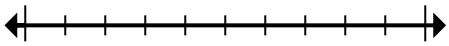

Round 629,685 to the nearest thousand.

3)

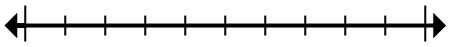

Round 1,832,595 to the nearest thousand.

4)

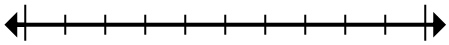

Round 122,944 to the nearest hundred thousand.

5)

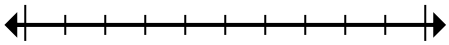

Round 24,550 to the nearest hundred.

6)

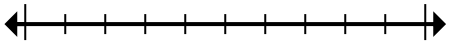

Round 407,382 to the nearest hundred thousand.

7)

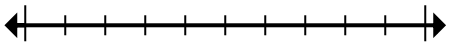

Round 37,943 to the nearest ten thousand.

8)

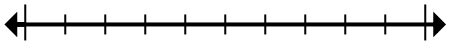

Round 4,600,065 to the nearest ten thousand.

9)

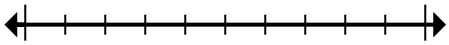

Round 75,765 to the nearest ten thousand.

10)

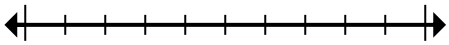

Round 8,223 to the nearest thousand.

11)

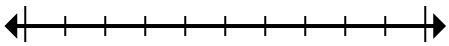

Round 104 to the nearest hundred.

12)

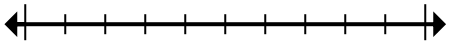

Round 108,051 to the nearest hundred.

Answers

1. _____
2. _____
3. _____
4. _____
5. _____
6. _____
7. _____
8. _____
9. _____
10. _____
11. _____
12. _____

1-10	92	83	75	67	58	50	42	33	25	17
11-12	8	0								