Determining Shape Transformation

Name:

Determine if the shape is translating (slide), rotating (turn) or reflecting (flip).

1)

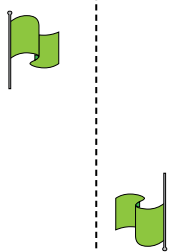

2)

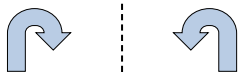

3)

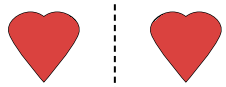

4)

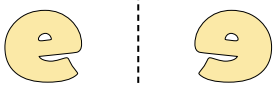

5)

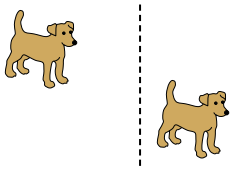

6)

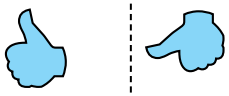

7)

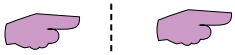

8)

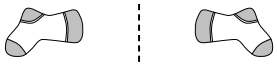

9)

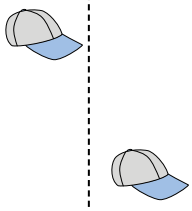

10)

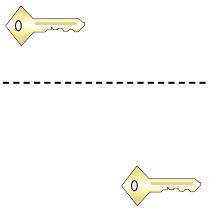

11)

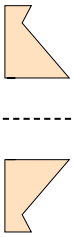

12)

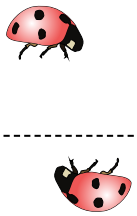

13)

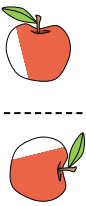

14)

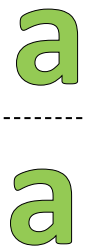

15)

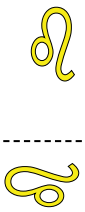

Answers

1. _____
2. _____
3. _____
4. _____
5. _____
6. _____
7. _____
8. _____
9. _____
10. _____
11. _____
12. _____
13. _____
14. _____
15. _____

1-10	93	87	80	73	67	60	53	47	40	33
11-15	27	20	13	7	0					

Determining Shape Transformation

Name: **Answer Key**

Determine if the shape is translating (slide), rotating (turn) or reflecting (flip).

1)

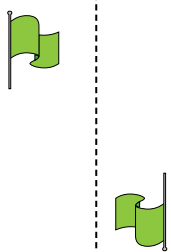

2)

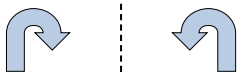

3)

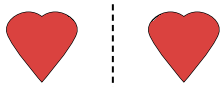

4)

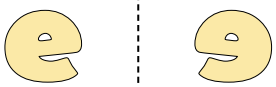

5)

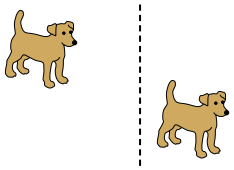

6)

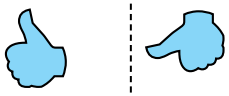

7)

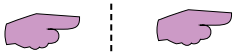

8)

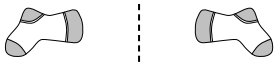

9)

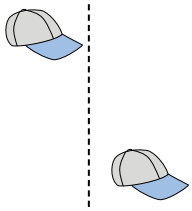

10)

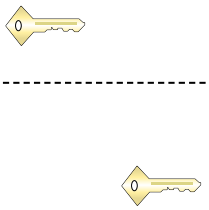

11)

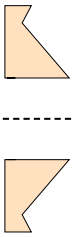

12)

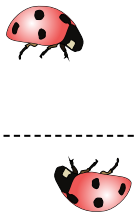

13)

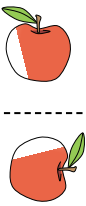

14)

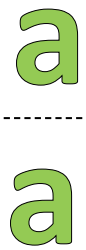

15)

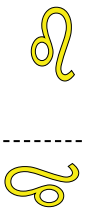

Answers

1. rotating
2. reflecting
3. reflecting
4. reflecting
5. translating
6. rotating
7. translating
8. reflecting
9. translating
10. translating
11. reflecting
12. rotating
13. rotating
14. translating
15. rotating

1-10	93	87	80	73	67	60	53	47	40	33
11-15	27	20	13	7	0					

Determining Shape Transformation Name:

Determine if the shape is translating (slide), rotating (turn) or reflecting (flip).

1)

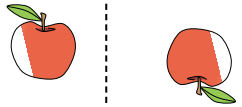

2)

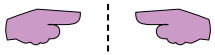

3)

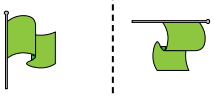

4)

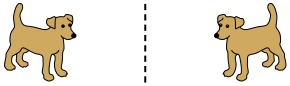

5)

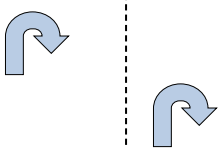

6)

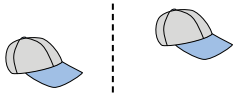

7)

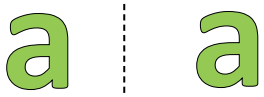

8)

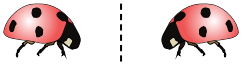

9)

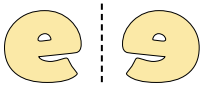

10)

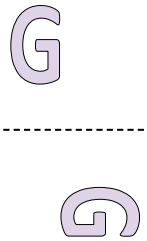

11)

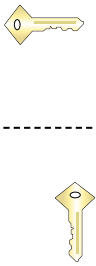

12)

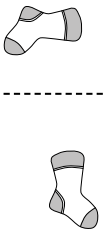

13)

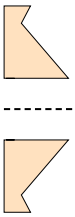

14)

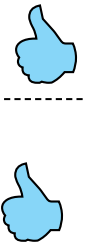

15)

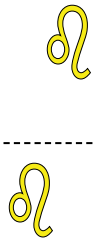

Answers

1. _____
2. _____
3. _____
4. _____
5. _____
6. _____
7. _____
8. _____
9. _____
10. _____
11. _____
12. _____
13. _____
14. _____
15. _____

1-10	93	87	80	73	67	60	53	47	40	33
11-15	27	20	13	7	0					

Determining Shape Transformation

Name: **Answer Key**

Determine if the shape is translating (slide), rotating (turn) or reflecting (flip).

1)

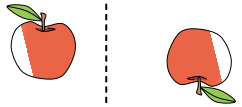

2)

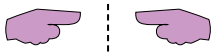

3)

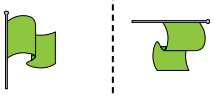

4)

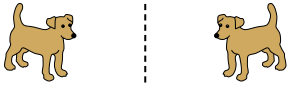

5)

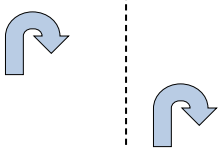

6)

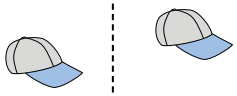

7)

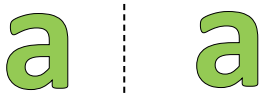

8)

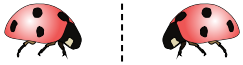

9)

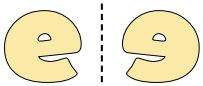

10)

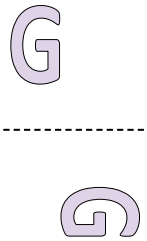

11)

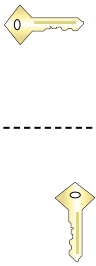

12)

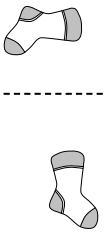

13)

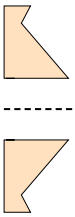

14)

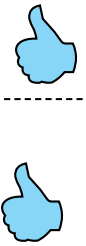

15)

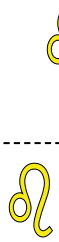

Answers

1. rotating
2. reflecting
3. rotating
4. reflecting
5. translating
6. translating
7. translating
8. reflecting
9. reflecting
10. rotating
11. rotating
12. rotating
13. reflecting
14. translating
15. translating

1-10	93	87	80	73	67	60	53	47	40	33
11-15	27	20	13	7	0					

Determining Shape Transformation Name:

Determine if the shape is translating (slide), rotating (turn) or reflecting (flip).

1)

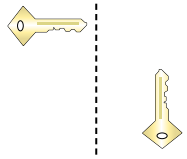

2)

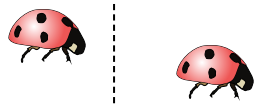

3)

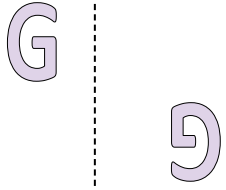

4)

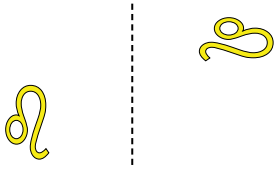

5)

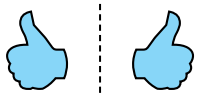

6)

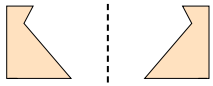

7)

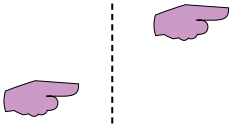

8)

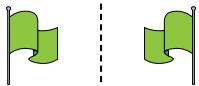

9)

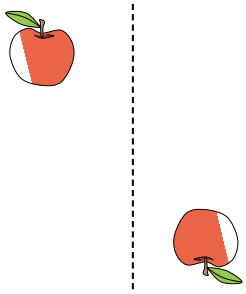

10)

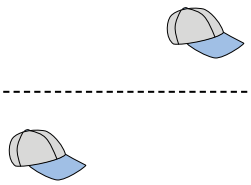

11)

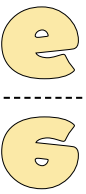

12)

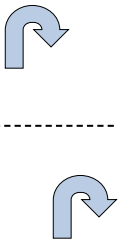

13)

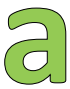

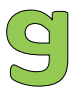

14)

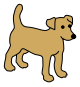

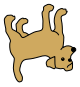

15)

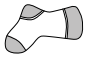

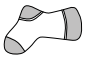

Answers

1. _____
2. _____
3. _____
4. _____
5. _____
6. _____
7. _____
8. _____
9. _____
10. _____
11. _____
12. _____
13. _____
14. _____
15. _____

1-10	93	87	80	73	67	60	53	47	40	33
11-15	27	20	13	7	0					

Determining Shape Transformation

Name: **Answer Key**

Determine if the shape is translating (slide), rotating (turn) or reflecting (flip).

1)

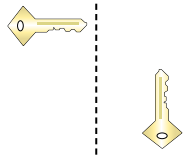

2)

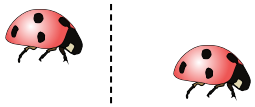

3)

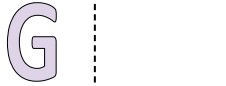

4)

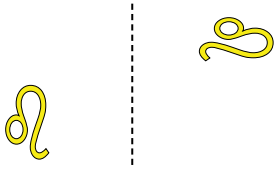

5)

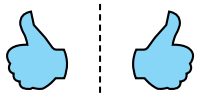

6)

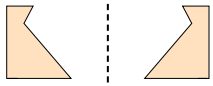

7)

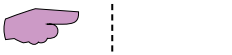

8)

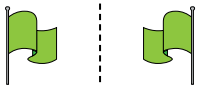

9)

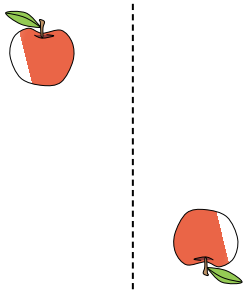

10)

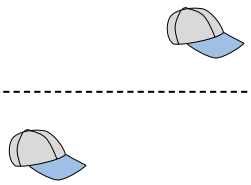

11)

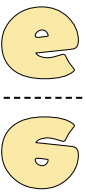

12)

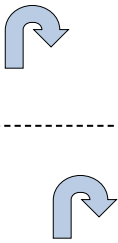

13)

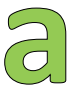

14)

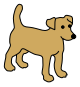

15)

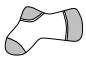

Answers

1. rotating
2. translating
3. rotating
4. rotating
5. reflecting
6. reflecting
7. translating
8. reflecting
9. rotating
10. translating
11. reflecting
12. translating
13. reflecting
14. reflecting
15. translating

1-10	93	87	80	73	67	60	53	47	40	33
11-15	27	20	13	7	0					

Determining Shape Transformation Name:

Determine if the shape is translating (slide), rotating (turn) or reflecting (flip).

1)

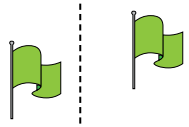

2)

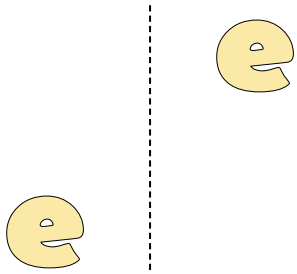

3)

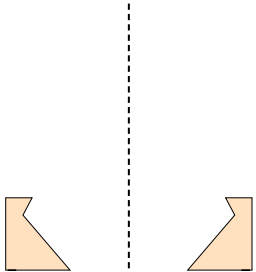

4)

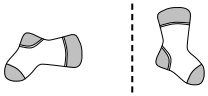

5)

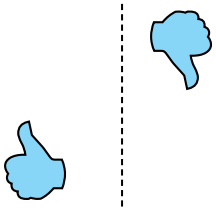

6)

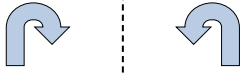

7)

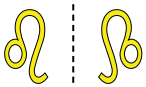

8)

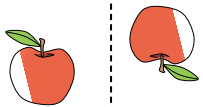

9)

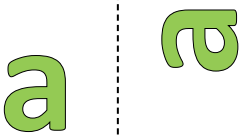

10)

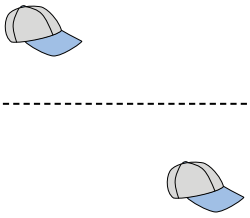

11)

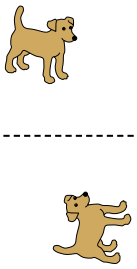

12)

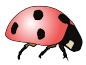

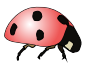

13)

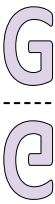

14)

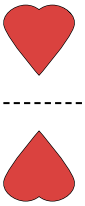

15)

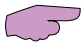

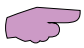

Answers

1. _____
2. _____
3. _____
4. _____
5. _____
6. _____
7. _____
8. _____
9. _____
10. _____
11. _____
12. _____
13. _____
14. _____
15. _____

1-10	93	87	80	73	67	60	53	47	40	33
11-15	27	20	13	7	0					

Determining Shape Transformation Name: **Answer Key**

Determine if the shape is translating (slide), rotating (turn) or reflecting (flip).

1)

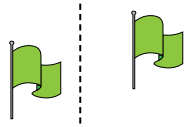

2)

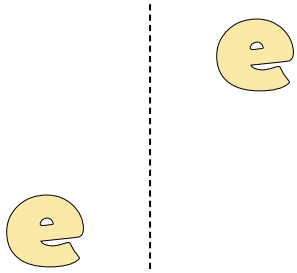

3)

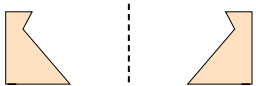

4)

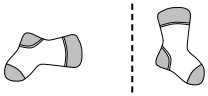

5)

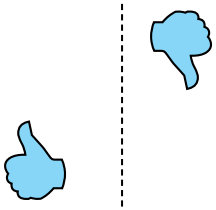

6)

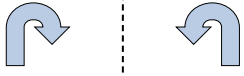

7)

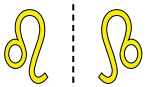

8)

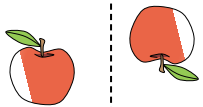

9)

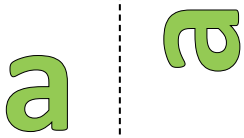

10)

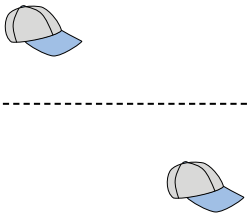

11)

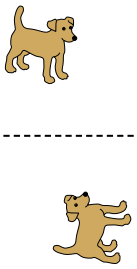

12)

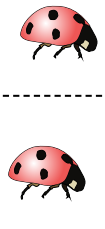

13)

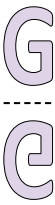

14)

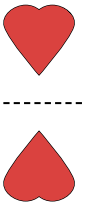

15)

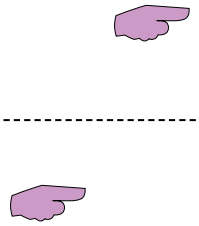

Answers

1. translating
2. translating
3. reflecting
4. rotating
5. rotating
6. reflecting
7. reflecting
8. rotating
9. rotating
10. translating
11. rotating
12. translating
13. reflecting
14. reflecting
15. translating

1-10	93	87	80	73	67	60	53	47	40	33
11-15	27	20	13	7	0					

Determining Shape Transformation Name:

Determine if the shape is translating (slide), rotating (turn) or reflecting (flip).

1)

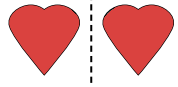

2)

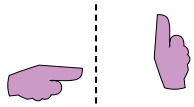

3)

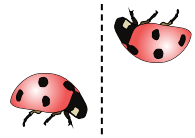

4)

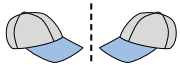

5)

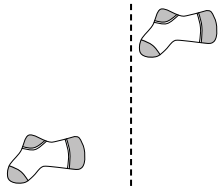

6)

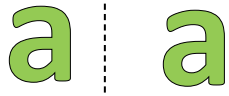

7)

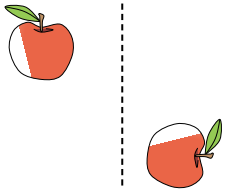

8)

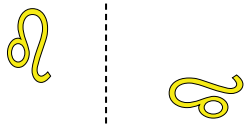

9)

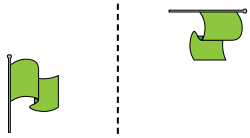

10)

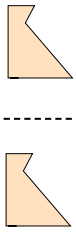

11)

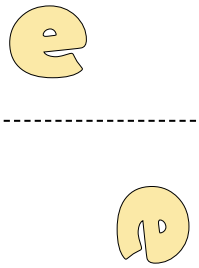

12)

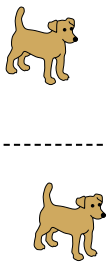

13)

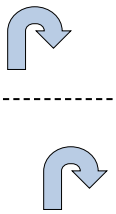

14)

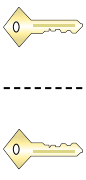

15)

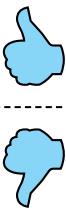

Answers

1. _____
2. _____
3. _____
4. _____
5. _____
6. _____
7. _____
8. _____
9. _____
10. _____
11. _____
12. _____
13. _____
14. _____
15. _____

1-10	93	87	80	73	67	60	53	47	40	33
11-15	27	20	13	7	0					

Determining Shape Transformation

Name: **Answer Key**

Determine if the shape is translating (slide), rotating (turn) or reflecting (flip).

1)

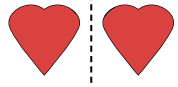

2)

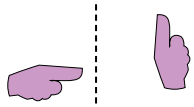

3)

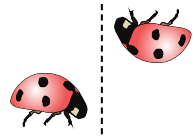

4)

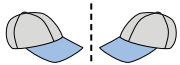

5)

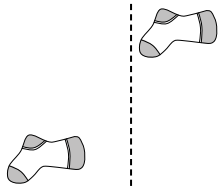

6)

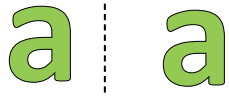

7)

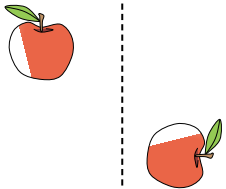

8)

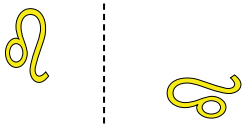

9)

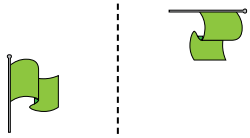

10)

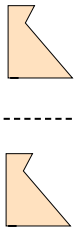

11)

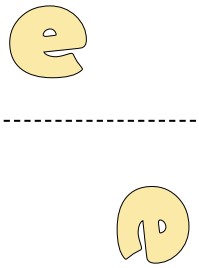

12)

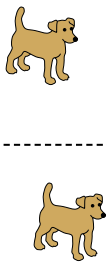

13)

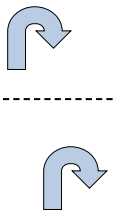

14)

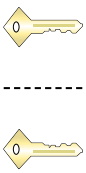

15)

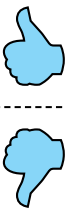

Answers

1. reflecting
2. rotating
3. rotating
4. reflecting
5. translating
6. translating
7. rotating
8. rotating
9. rotating
10. translating
11. rotating
12. translating
13. translating
14. reflecting
15. reflecting

1-10	93	87	80	73	67	60	53	47	40	33
11-15	27	20	13	7	0					

Determining Shape Transformation Name:

Determine if the shape is translating (slide), rotating (turn) or reflecting (flip).

1)

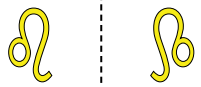

2)

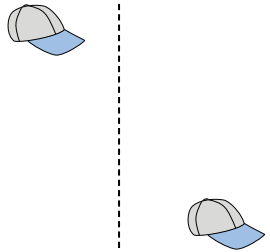

3)

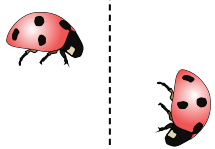

4)

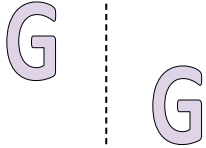

5)

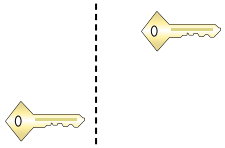

6)

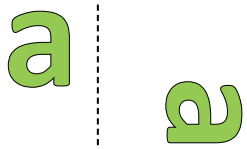

7)

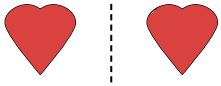

8)

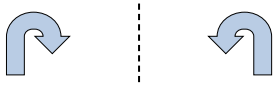

9)

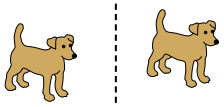

10)

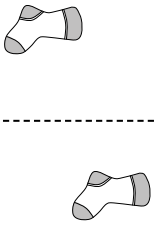

11)

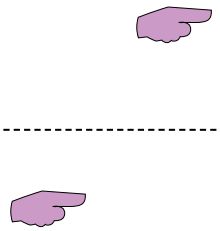

12)

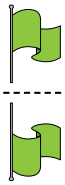

13)

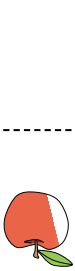

14)

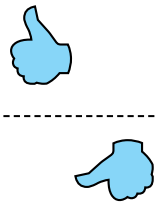

15)

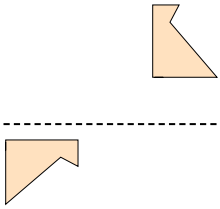

Answers

1. _____
2. _____
3. _____
4. _____
5. _____
6. _____
7. _____
8. _____
9. _____
10. _____
11. _____
12. _____
13. _____
14. _____
15. _____

1-10	93	87	80	73	67	60	53	47	40	33
11-15	27	20	13	7	0					

Determining Shape Transformation Name: **Answer Key**

Determine if the shape is translating (slide), rotating (turn) or reflecting (flip).

1)

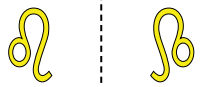

2)

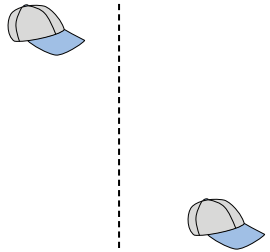

3)

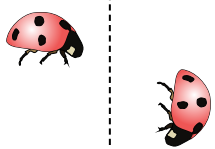

4)

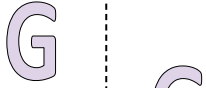

5)

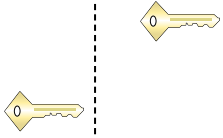

6)

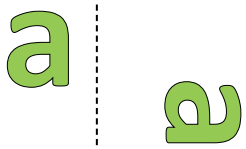

7)

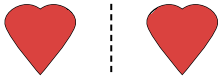

8)

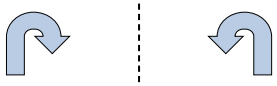

9)

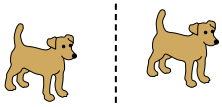

10)

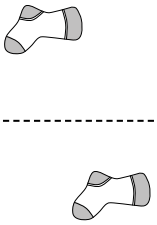

11)

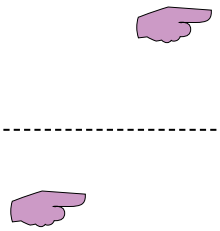

12)

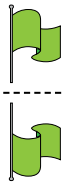

13)

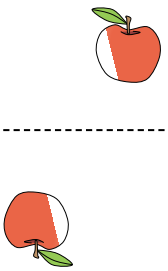

14)

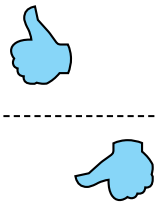

15)

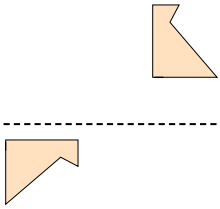

Answers

1. reflecting
2. translating
3. rotating
4. translating
5. translating
6. rotating
7. reflecting
8. reflecting
9. translating
10. translating
11. translating
12. reflecting
13. rotating
14. rotating
15. rotating

1-10	93	87	80	73	67	60	53	47	40	33
11-15	27	20	13	7	0					

Determining Shape Transformation Name:

Determine if the shape is translating (slide), rotating (turn) or reflecting (flip).

1)

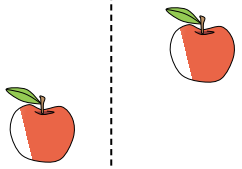

2)

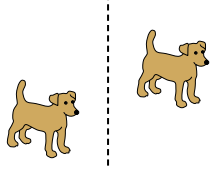

3)

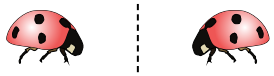

4)

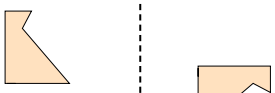

5)

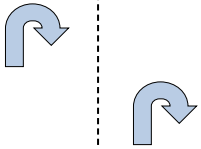

6)

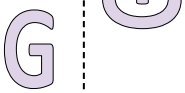

7)

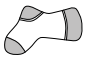

8)

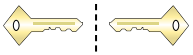

9)

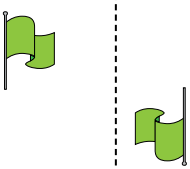

10)

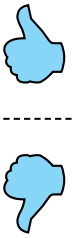

11)

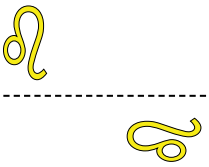

12)

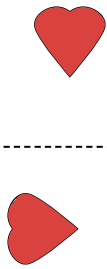

13)

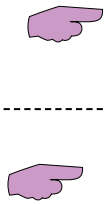

14)

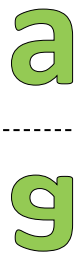

15)

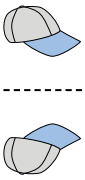

Answers

1. _____
2. _____
3. _____
4. _____
5. _____
6. _____
7. _____
8. _____
9. _____
10. _____
11. _____
12. _____
13. _____
14. _____
15. _____

1-10	93	87	80	73	67	60	53	47	40	33
11-15	27	20	13	7	0					

Determining Shape Transformation

Name: **Answer Key**

Determine if the shape is translating (slide), rotating (turn) or reflecting (flip).

1)

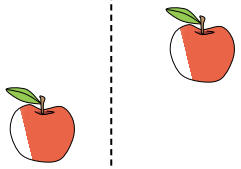

2)

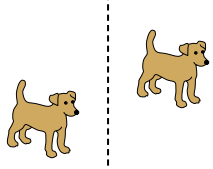

3)

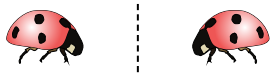

4)

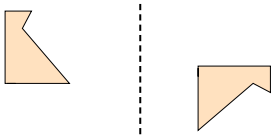

5)

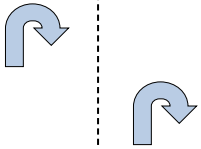

6)

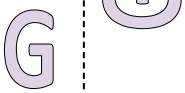

7)

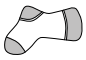

8)

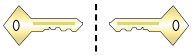

9)

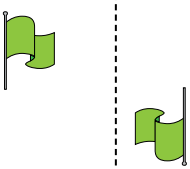

10)

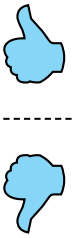

11)

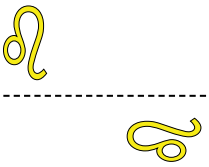

12)

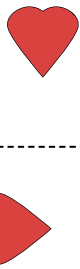

13)

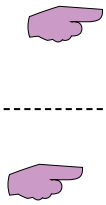

14)

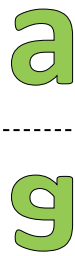

15)

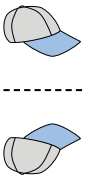

Answers

1. translating
2. translating
3. reflecting
4. rotating
5. translating
6. rotating
7. rotating
8. reflecting
9. rotating
10. reflecting
11. rotating
12. rotating
13. translating
14. reflecting
15. reflecting

1-10	93	87	80	73	67	60	53	47	40	33
11-15	27	20	13	7	0					

Determining Shape Transformation Name:

Determine if the shape is translating (slide), rotating (turn) or reflecting (flip).

1)

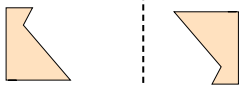

2)

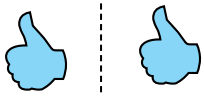

3)

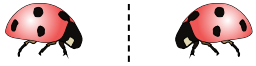

4)

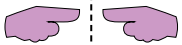

5)

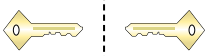

6)

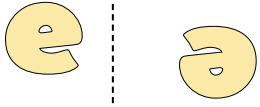

7)

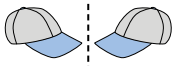

8)

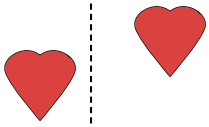

9)

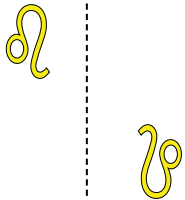

10)

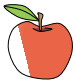

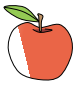

11)

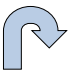

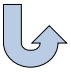

12)

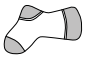

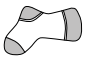

13)

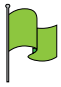

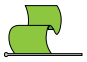

14)

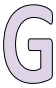

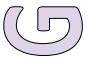

15)

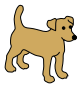

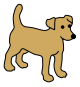

Answers

1. _____
2. _____
3. _____
4. _____
5. _____
6. _____
7. _____
8. _____
9. _____
10. _____
11. _____
12. _____
13. _____
14. _____
15. _____

1-10	93	87	80	73	67	60	53	47	40	33
11-15	27	20	13	7	0					

Determining Shape Transformation

Name: **Answer Key**

Determine if the shape is translating (slide), rotating (turn) or reflecting (flip).

1)

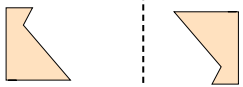

2)

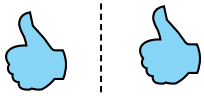

3)

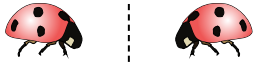

4)

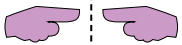

5)

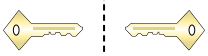

6)

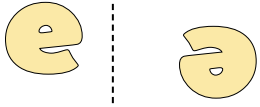

7)

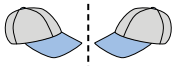

8)

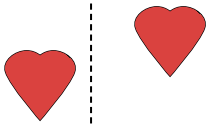

9)

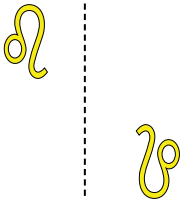

10)

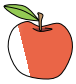

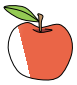

11)

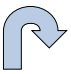

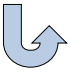

12)

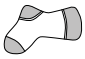

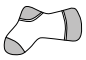

13)

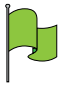

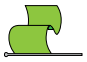

14)

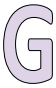

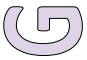

15)

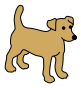

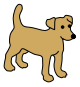

Answers

1. rotating
2. translating
3. reflecting
4. reflecting
5. reflecting
6. rotating
7. reflecting
8. translating
9. rotating
10. translating
11. reflecting
12. translating
13. rotating
14. rotating
15. translating

1-10	93	87	80	73	67	60	53	47	40	33
11-15	27	20	13	7	0					

Determining Shape Transformation Name:

Determine if the shape is translating (slide), rotating (turn) or reflecting (flip).

1)

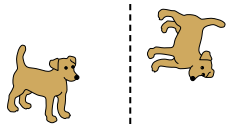

2)

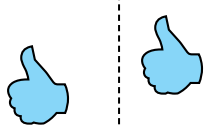

3)

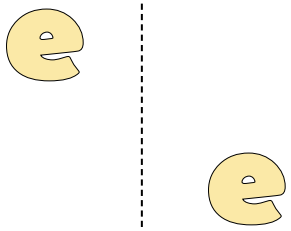

4)

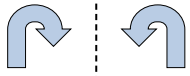

5)

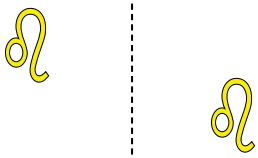

6)

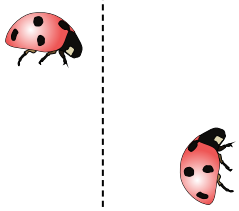

7)

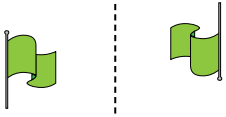

8)

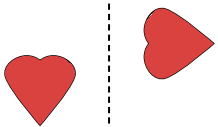

9)

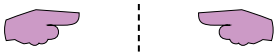

10)

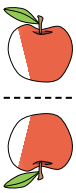

11)

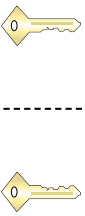

12)

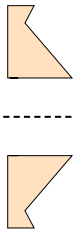

13)

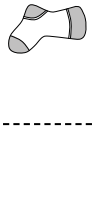

14)

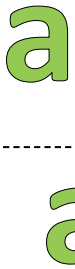

15)

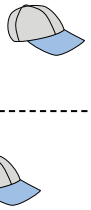

Answers

1. _____
2. _____
3. _____
4. _____
5. _____
6. _____
7. _____
8. _____
9. _____
10. _____
11. _____
12. _____
13. _____
14. _____
15. _____

1-10	93	87	80	73	67	60	53	47	40	33
11-15	27	20	13	7	0					

Determining Shape Transformation

Name: **Answer Key**

Determine if the shape is translating (slide), rotating (turn) or reflecting (flip).

1)

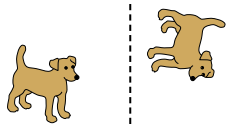

2)

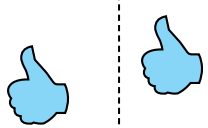

3)

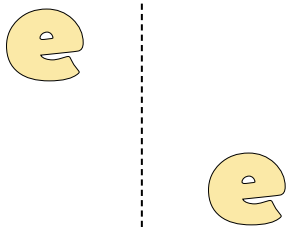

4)

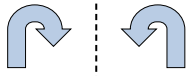

5)

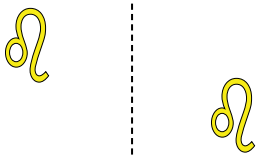

6)

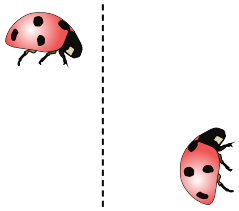

7)

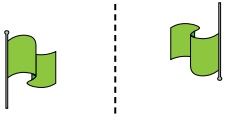

8)

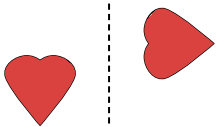

9)

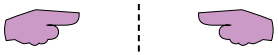

10)

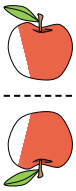

11)

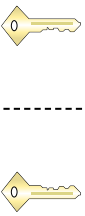

12)

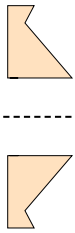

13)

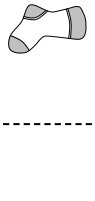

14)

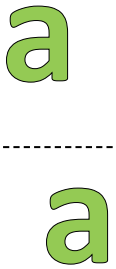

15)

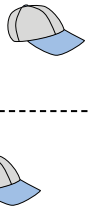

Answers

1. rotating
2. translating
3. translating
4. reflecting
5. translating
6. rotating
7. rotating
8. rotating
9. reflecting
10. reflecting
11. reflecting
12. reflecting
13. translating
14. translating
15. translating

1-10	93	87	80	73	67	60	53	47	40	33
11-15	27	20	13	7	0					

Determining Shape Transformation Name:

Determine if the shape is translating (slide), rotating (turn) or reflecting (flip).

1)

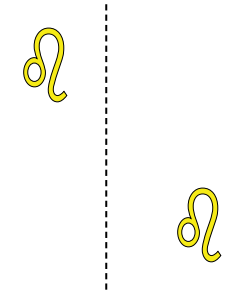

2)

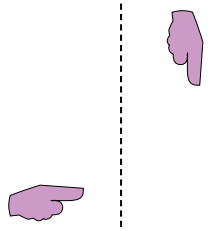

3)

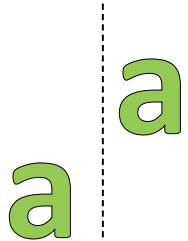

4)

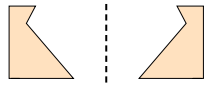

5)

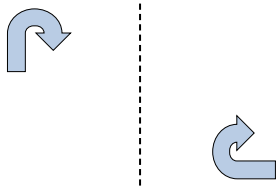

6)

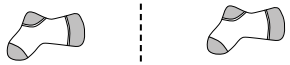

7)

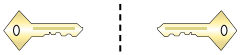

8)

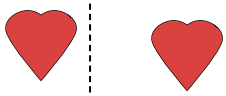

9)

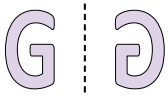

10)

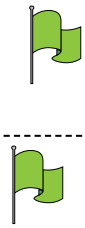

11)

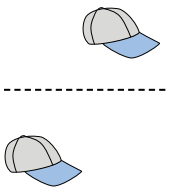

12)

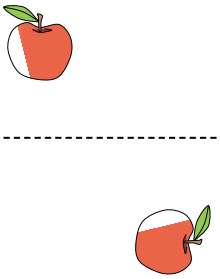

13)

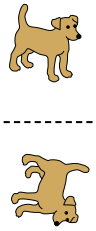

14)

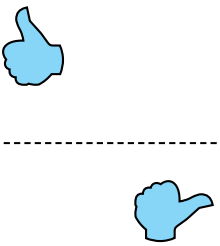

15)

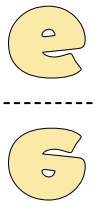

Answers

1. _____
2. _____
3. _____
4. _____
5. _____
6. _____
7. _____
8. _____
9. _____
10. _____
11. _____
12. _____
13. _____
14. _____
15. _____

1-10	93	87	80	73	67	60	53	47	40	33
11-15	27	20	13	7	0					

Determining Shape Transformation

Name: **Answer Key**

Determine if the shape is translating (slide), rotating (turn) or reflecting (flip).

1)

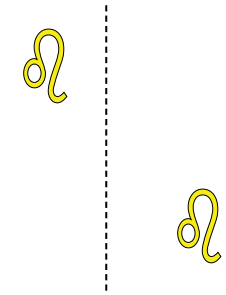

2)

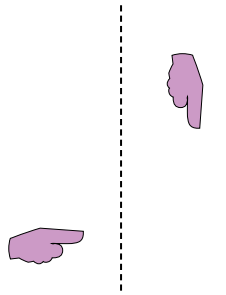

3)

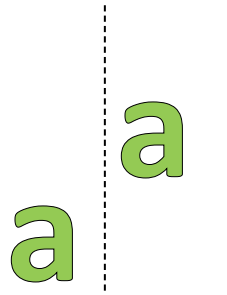

4)

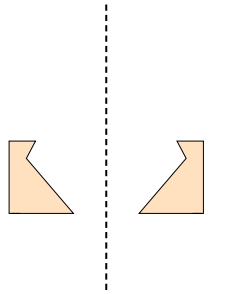

5)

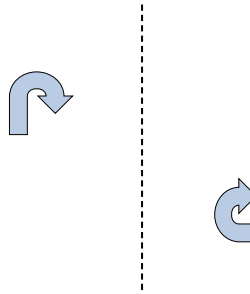

6)

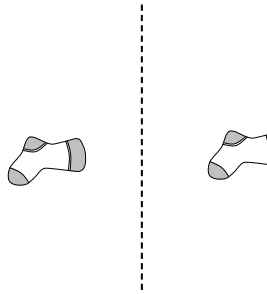

7)

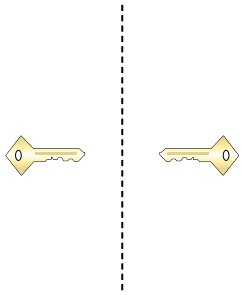

8)

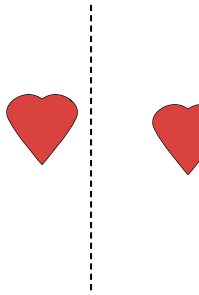

9)

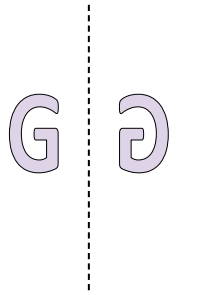

10)

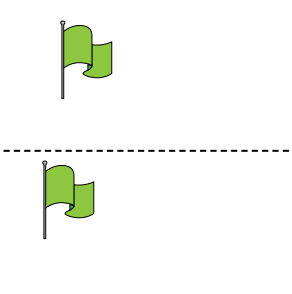

11)

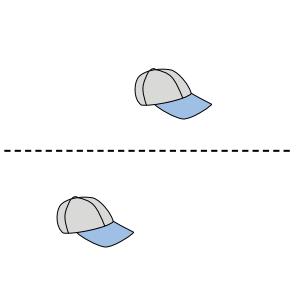

12)

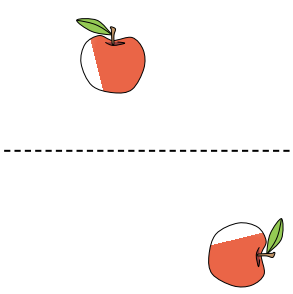

13)

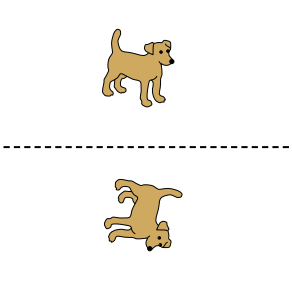

14)

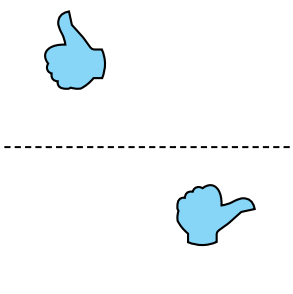

15)

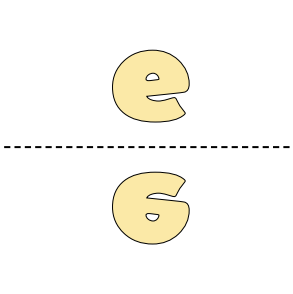

Answers

1. translating
2. rotating
3. translating
4. reflecting
5. rotating
6. translating
7. reflecting
8. translating
9. reflecting
10. translating
11. translating
12. rotating
13. rotating
14. rotating
15. reflecting

1-10	93	87	80	73	67	60	53	47	40	33
11-15	27	20	13	7	0					