Creating Clocks

Name:

Draw the hour and minute hand on the clock so it represents the time shown.

1) 8:00

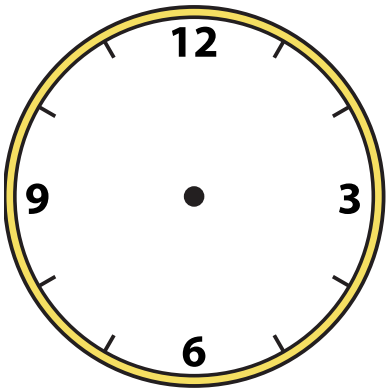

2) 9:45

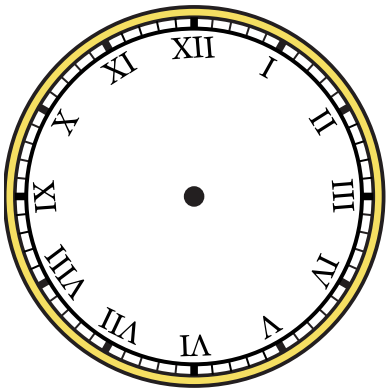

3) 7:45

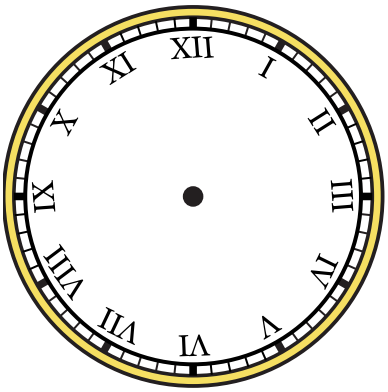

4) 6:00

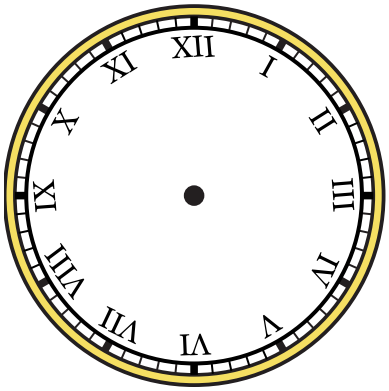

5)

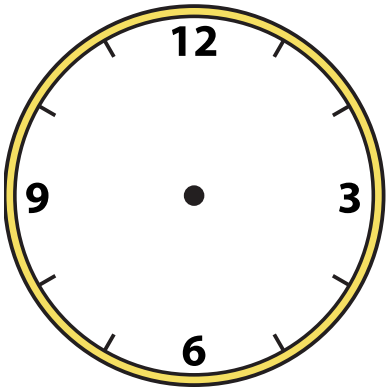

10:15

6) 9:30

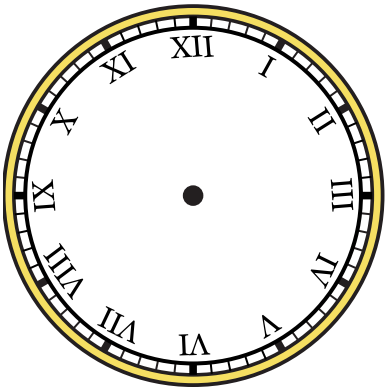

7) 4:30

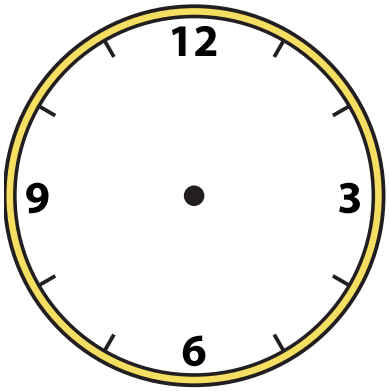

8) 2:15

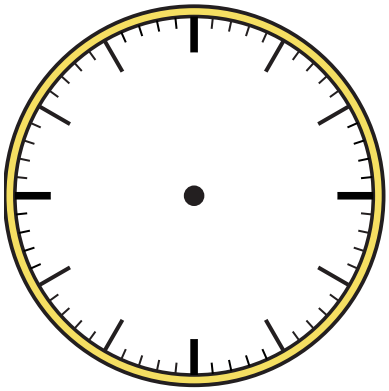

9)

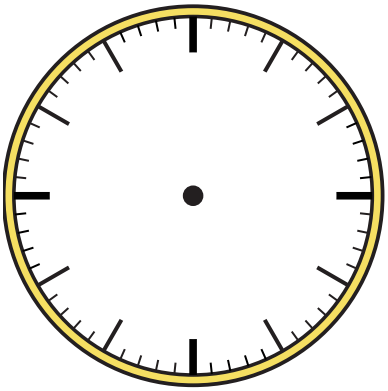

10:00

Creating Clocks

Name: **Answer Key**

Draw the hour and minute hand on the clock so it represents the time shown.

1) 8:00

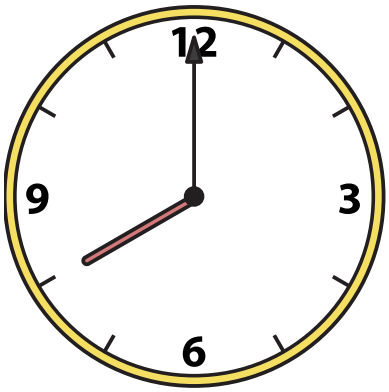

2) 9:45

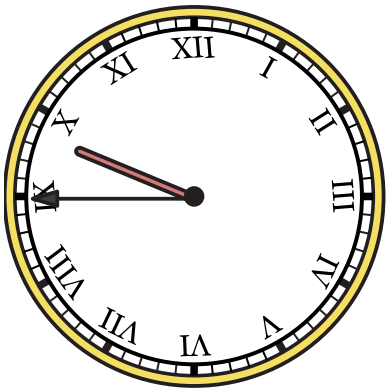

3) 7:45

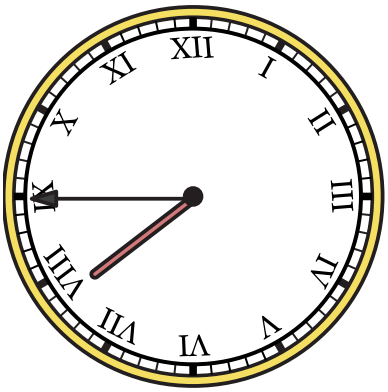

4) 6:00

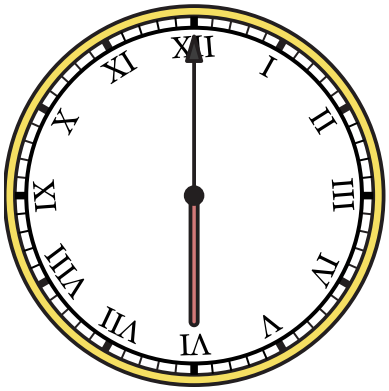

5)

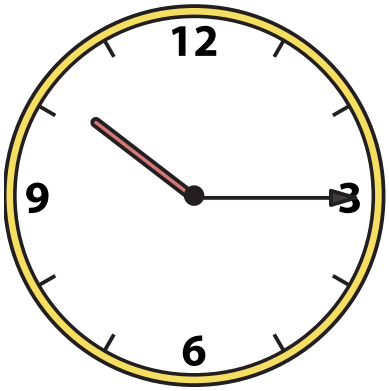

10:15

6) 9:30

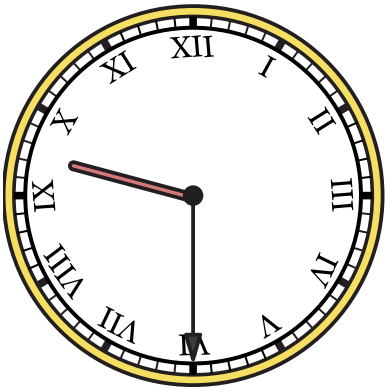

7) 4:30

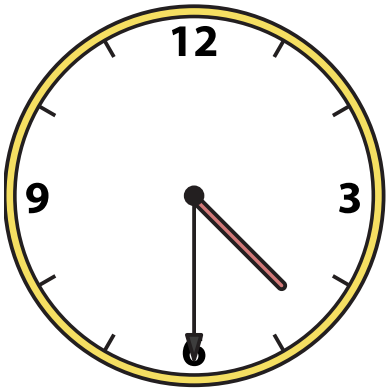

8) 2:15

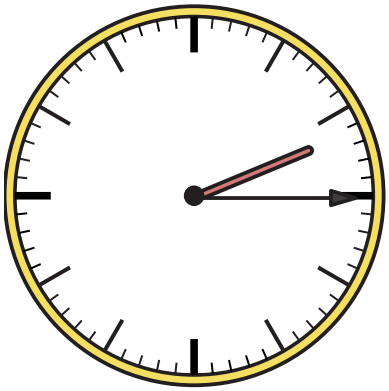

9)

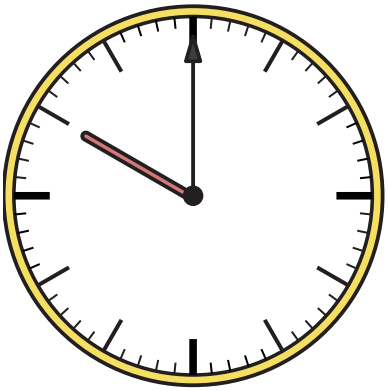

10:00

1-9	89	78	67	56	44	33	22	11	0