Creating Clocks Name:

Draw the hour and minute hand on the clock so it represents the time shown.

1)

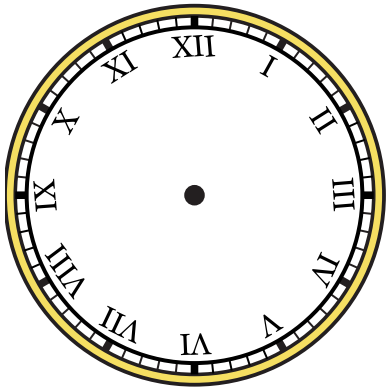

12:00

2) 9:15

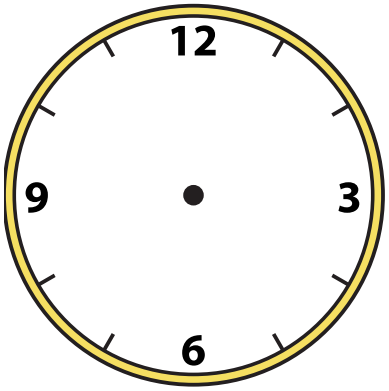

3) 8:00

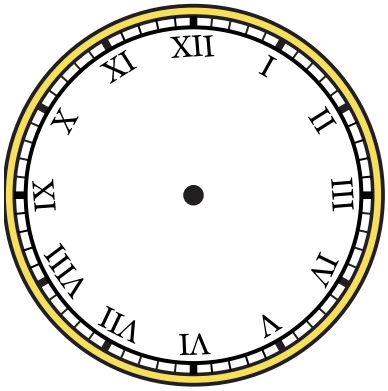

4) 2:00

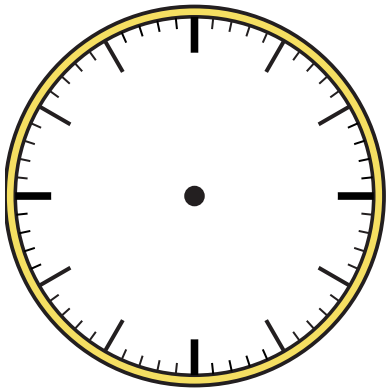

5)

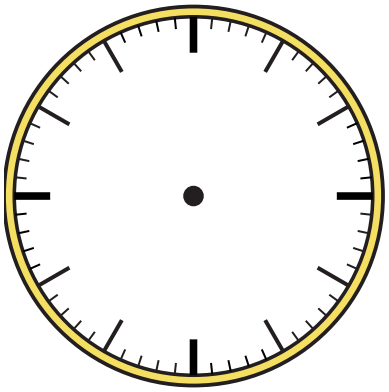

10:15

6) 4:30

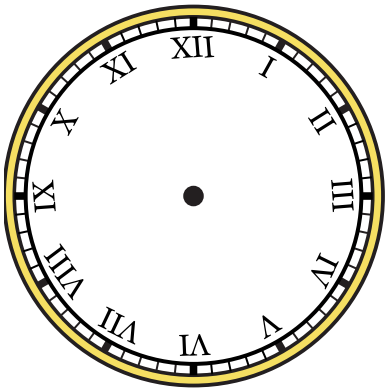

7) 5:30

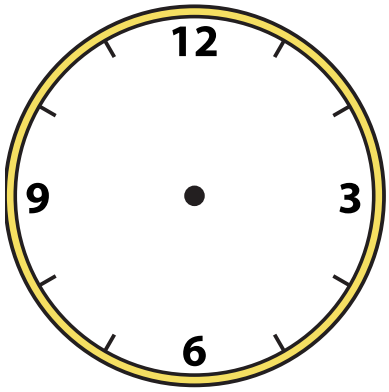

8)

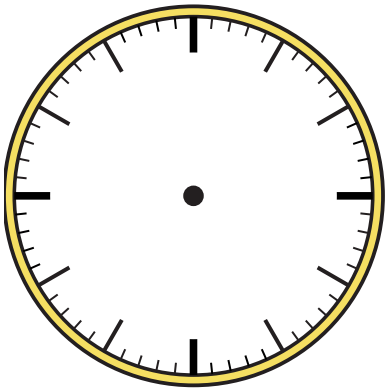

11:30

9) 9:45

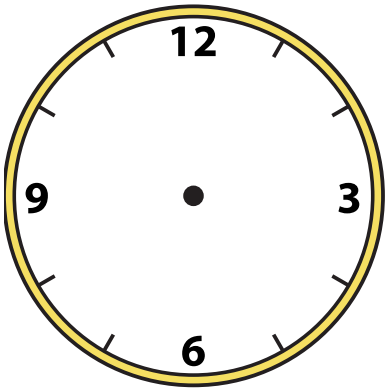

Creating Clocks Name: **Answer Key**

Draw the hour and minute hand on the clock so it represents the time shown.

1)

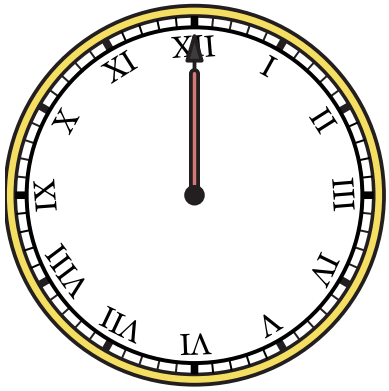

12:00

2) 9:15

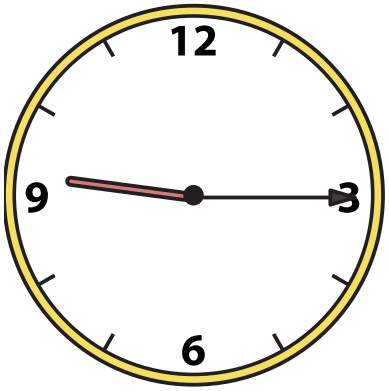

3) 8:00

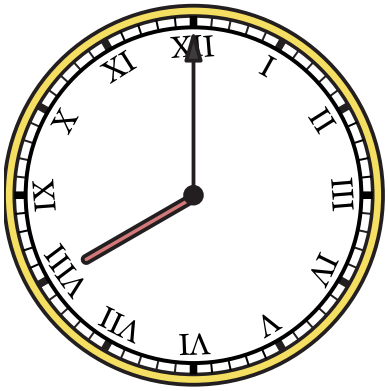

4) 2:00

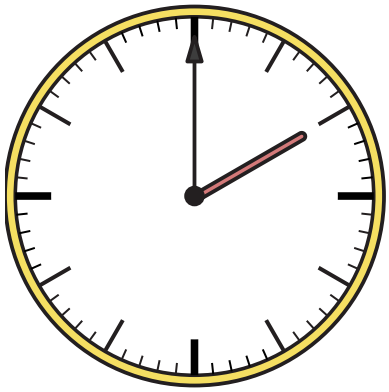

5)

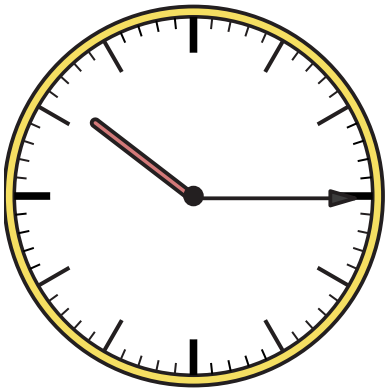

10:15

6) 4:30

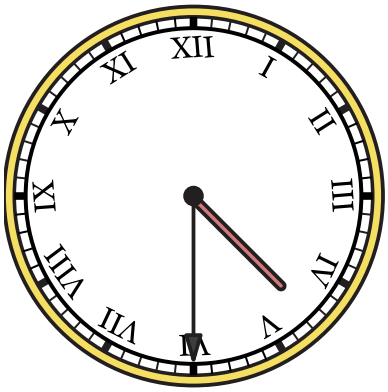

7) 5:30

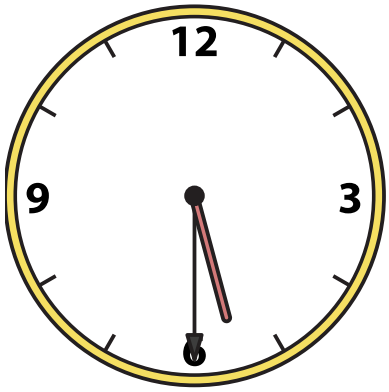

8)

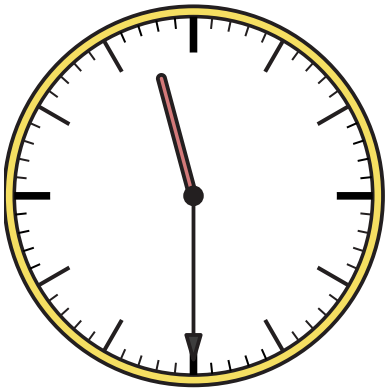

11:30

9) 9:45

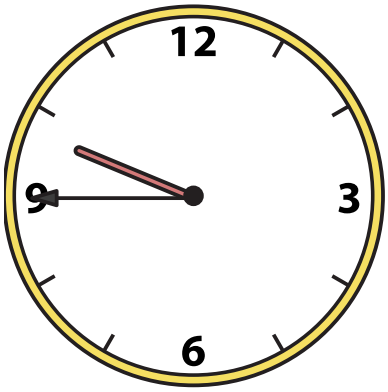

1-9	89	78	67	56	44	33	22	11	0