Creating Clocks Name:

Draw the hour and minute hand on the clock so it represents the time shown.

1) 3:30

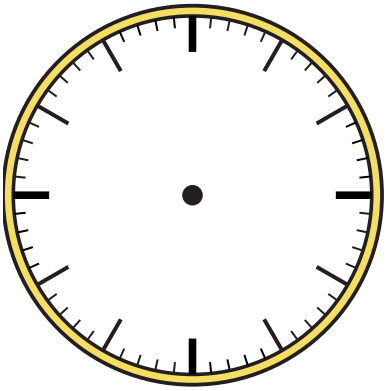

2) 3:15

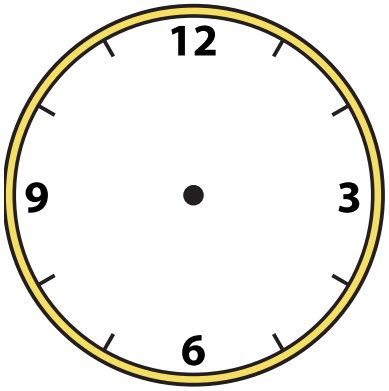

3) 4:30

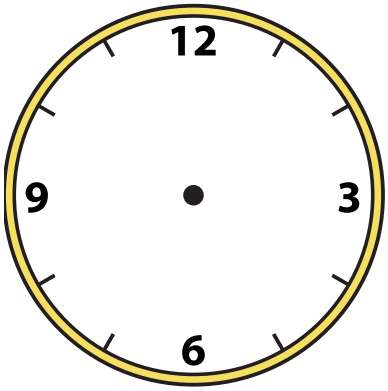

4) 8:00

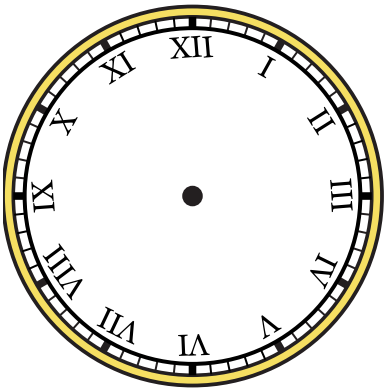

5) 1:00

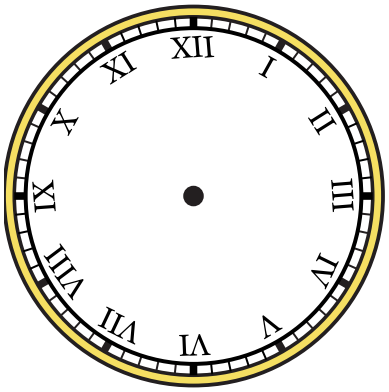

6) 9:15

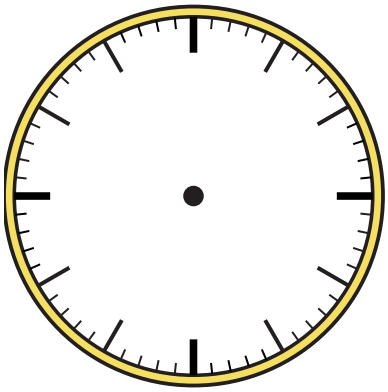

7) 7:15

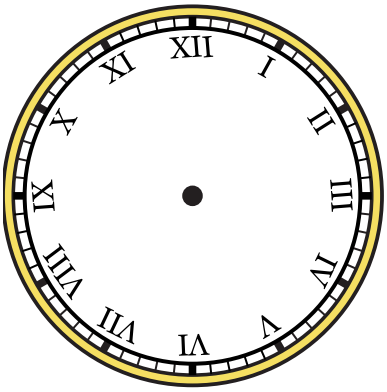

8) 1:30

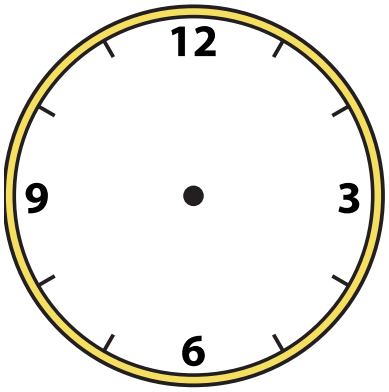

9) 5:00

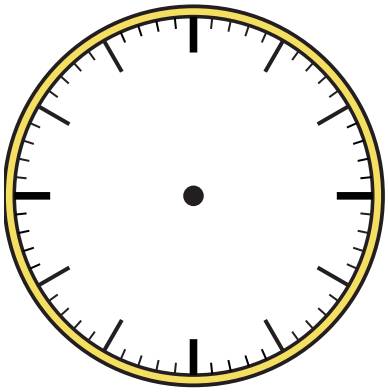

1-9	89	78	67	56	44	33	22	11	0

Creating Clocks Name: **Answer Key**

Draw the hour and minute hand on the clock so it represents the time shown.

1) 3:30

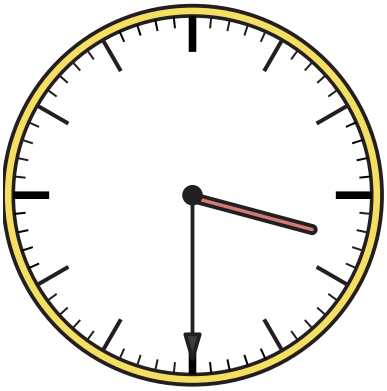

2) 3:15

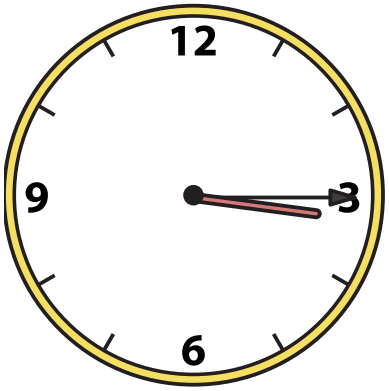

3) 4:30

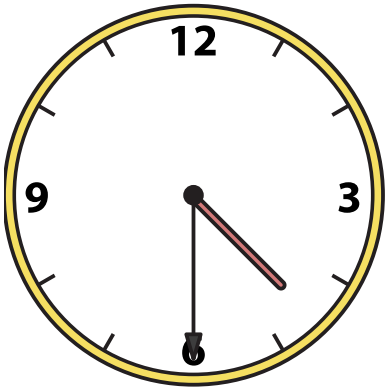

4) 8:00

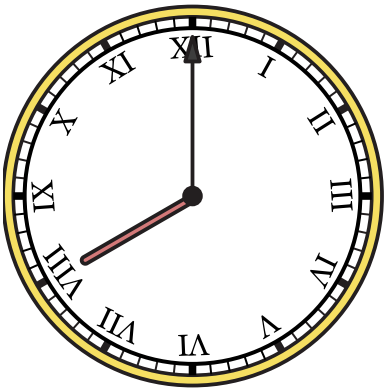

5) 1:00

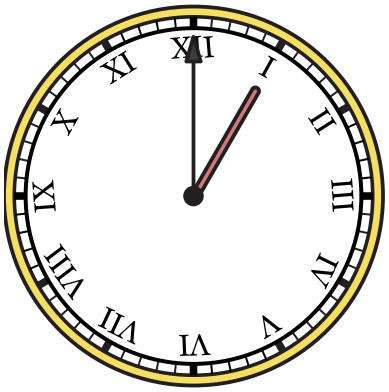

6) 9:15

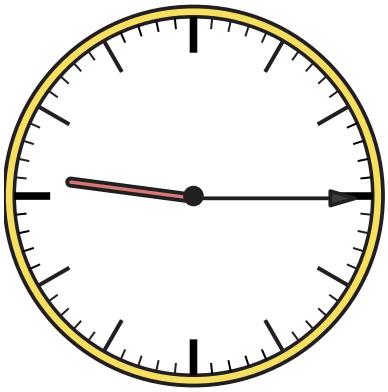

7) 7:15

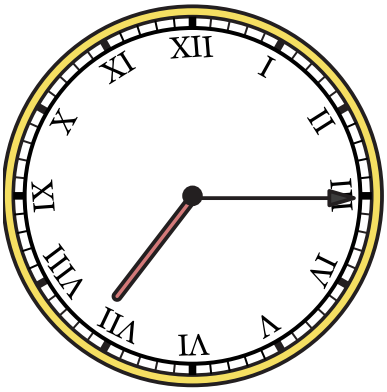

8) 1:30

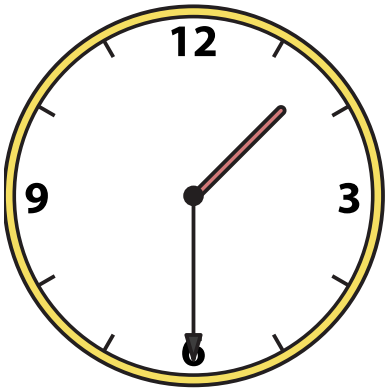

9) 5:00

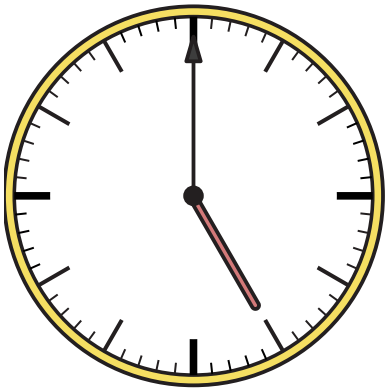

1-9	89	78	67	56	44	33	22	11	0