Creating Clocks Name:

Draw the hour and minute hand on the clock so it represents the time shown.

1) 7:30

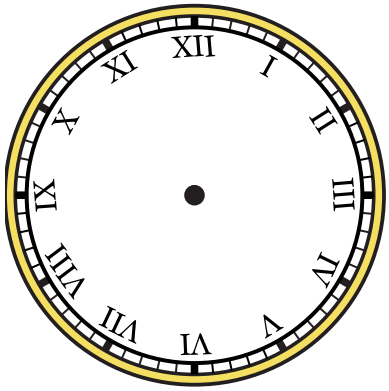

2) 3:00

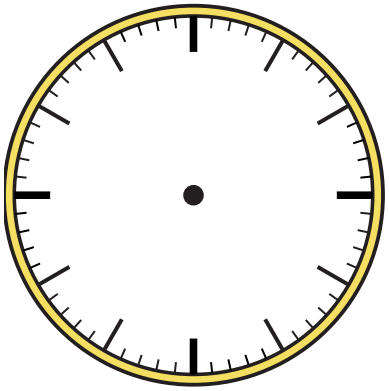

3) 4:15

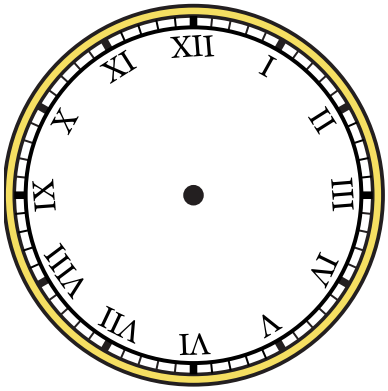

4) 3:15

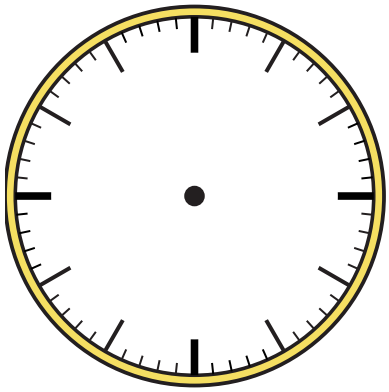

5) 2:15

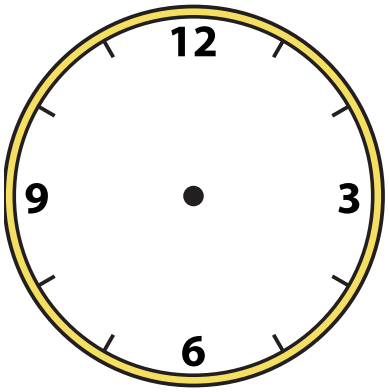

6)

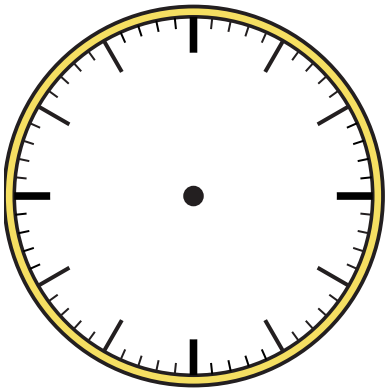

11:30

7) 6:30

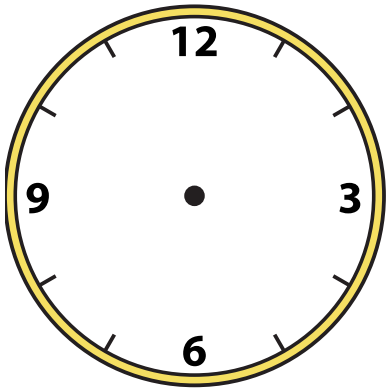

8) 5:45

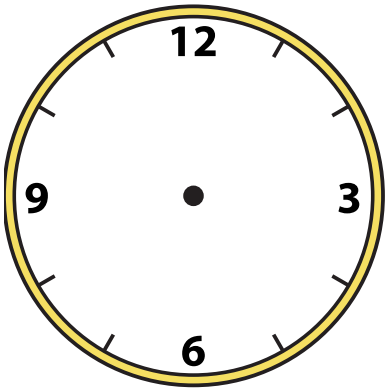

9)

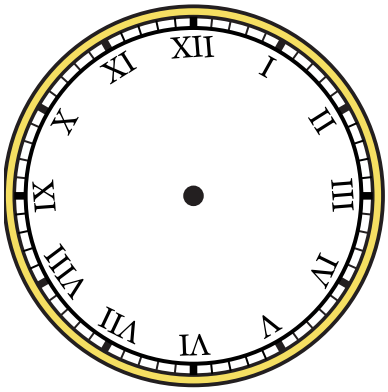

10:45

Creating Clocks Name: **Answer Key**

Draw the hour and minute hand on the clock so it represents the time shown.

1) 7:30

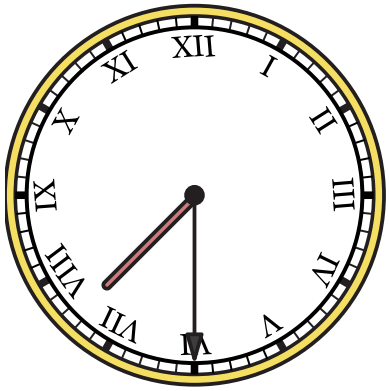

2) 3:00

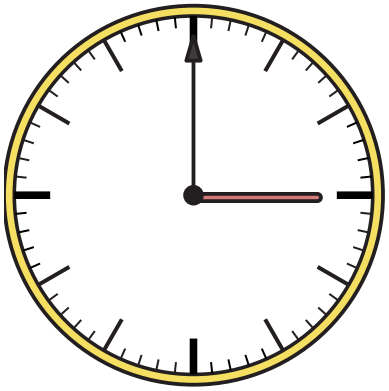

3) 4:15

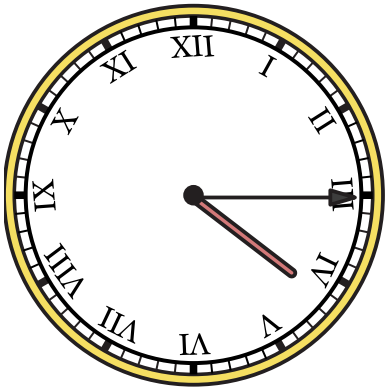

4) 3:15

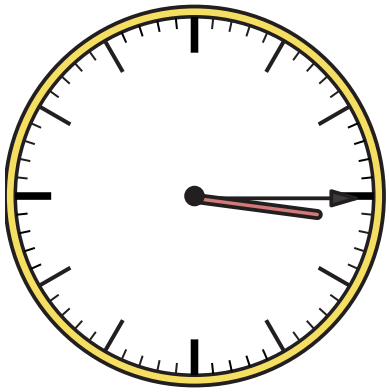

5) 2:15

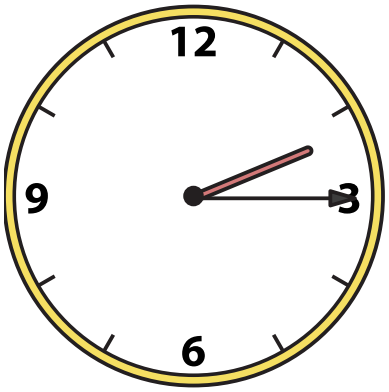

6)

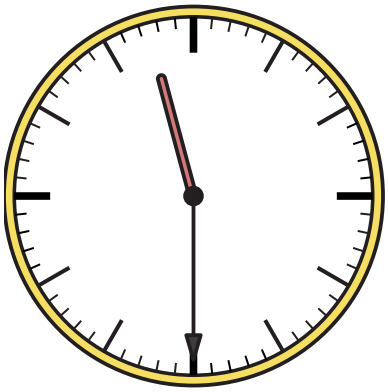

11:30

7) 6:30

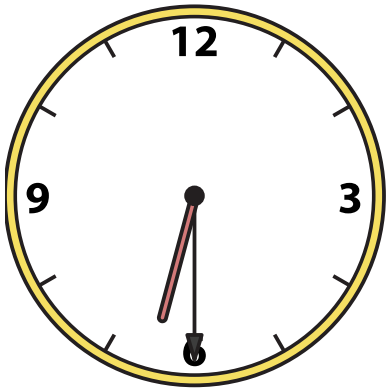

8) 5:45

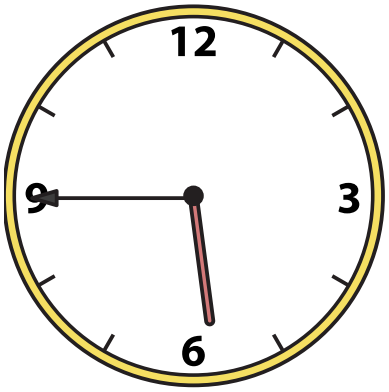

9)

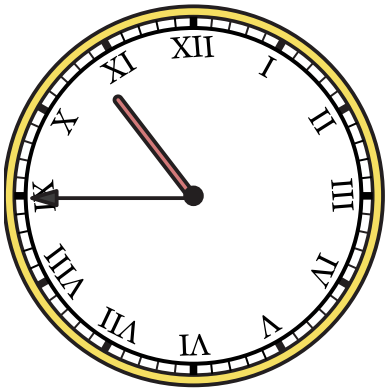

10:45