Creating Clocks Name:

Draw the hour and minute hand on the clock so it represents the time shown.

1)

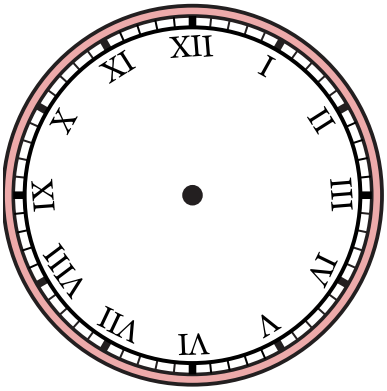

11:05

2) 3:34

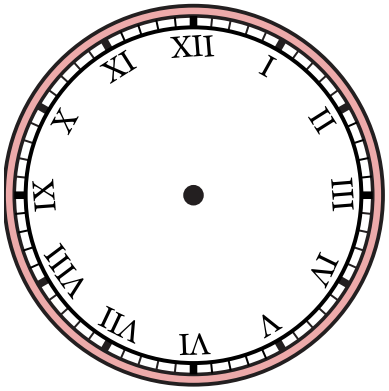

3) 4:03

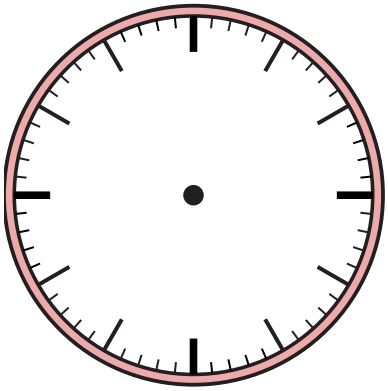

4)

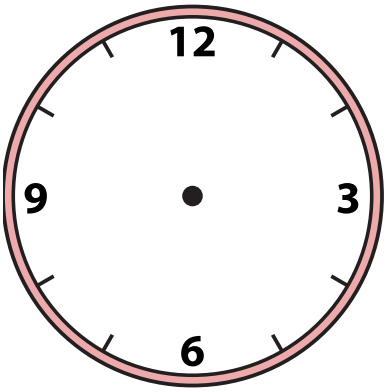

12:54

5) 7:01

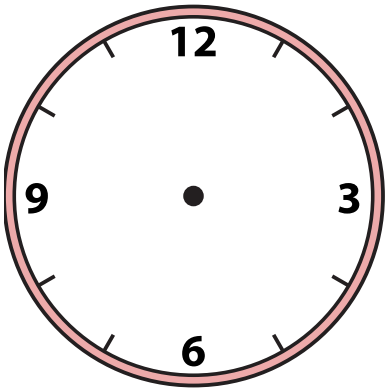

6) 9:03

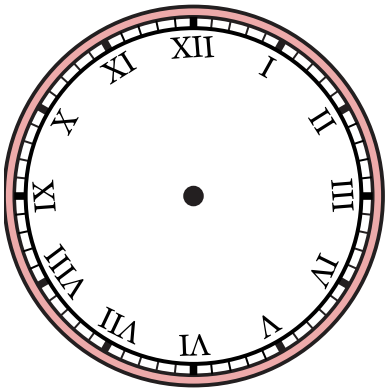

7)

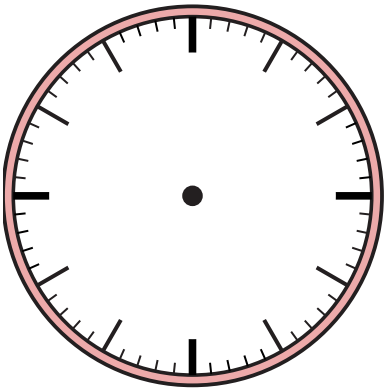

10:49

8) 5:39

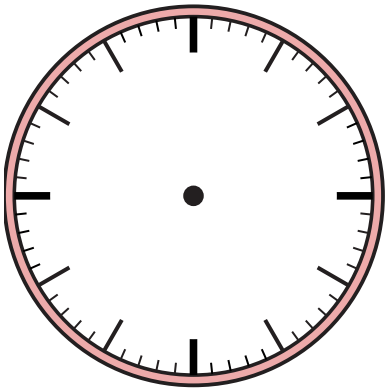

9) 3:31

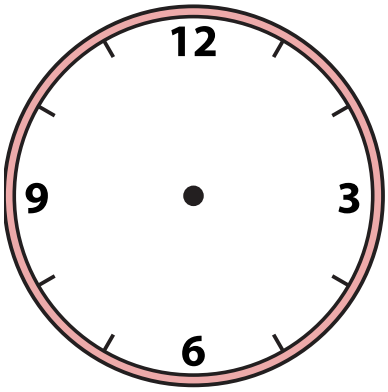

Creating Clocks Name: **Answer Key**

Draw the hour and minute hand on the clock so it represents the time shown.

1)

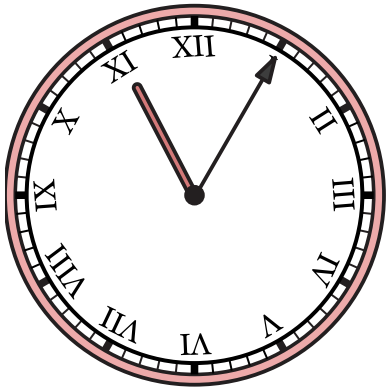

11:05

2) 3:34

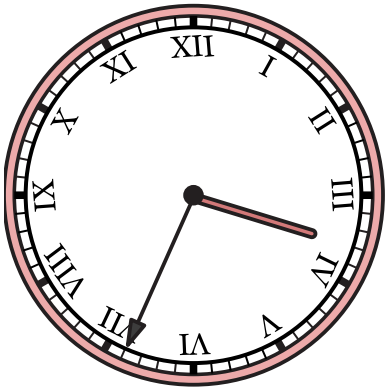

3) 4:03

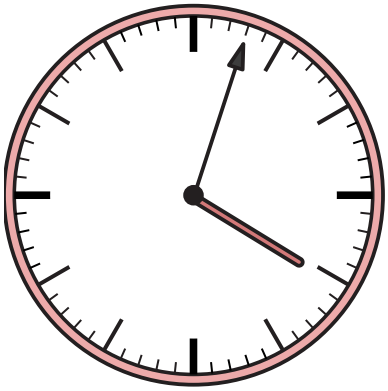

4)

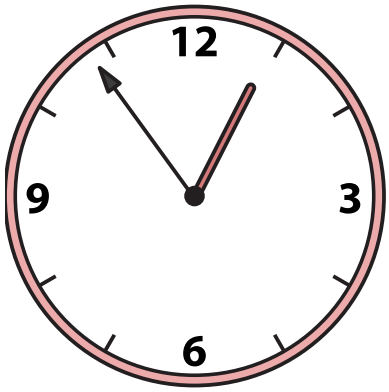

12:54

5) 7:01

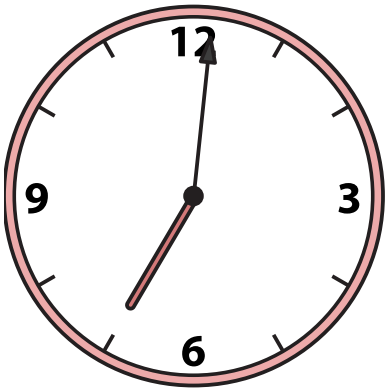

6) 9:03

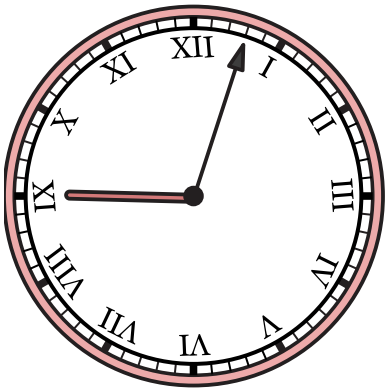

7)

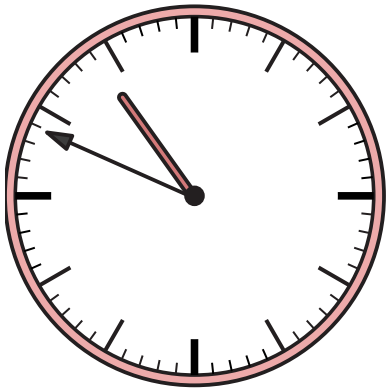

10:49

8) 5:39

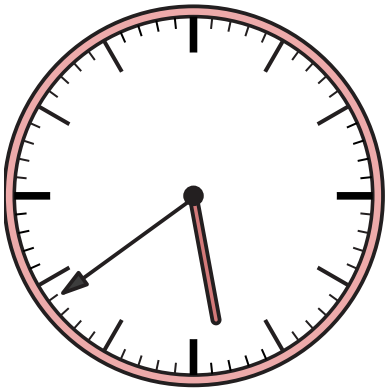

9) 3:31

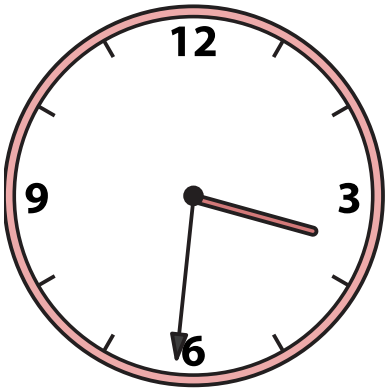