Creating Clocks Name:

Draw the hour and minute hand on the clock so it represents the time shown.

1) 7:20

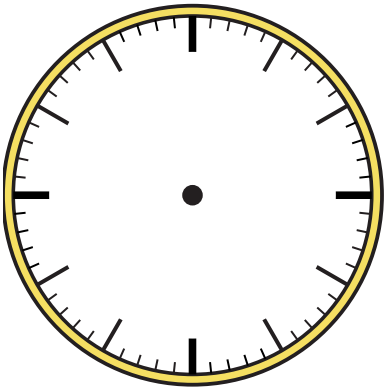

2)

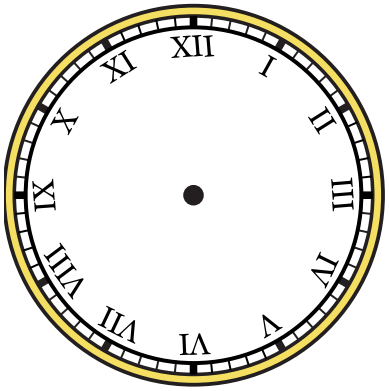

10:35

3) 5:45

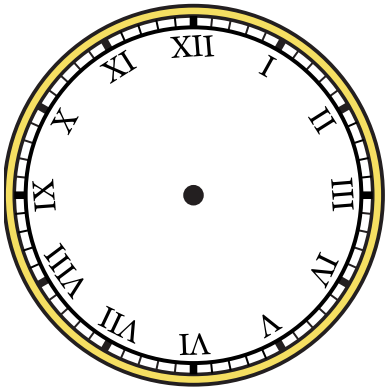

4)

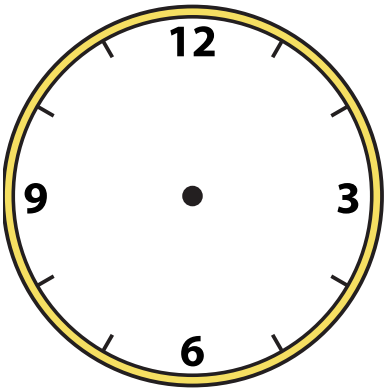

11:00

5) 5:15

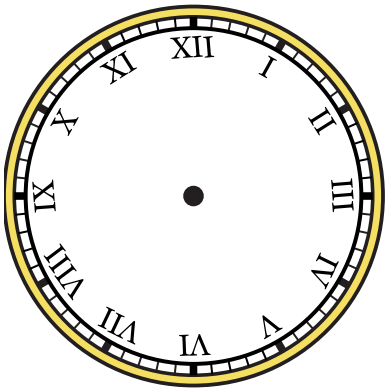

6)

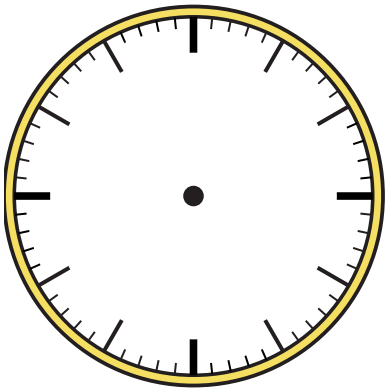

11:30

7) 7:55

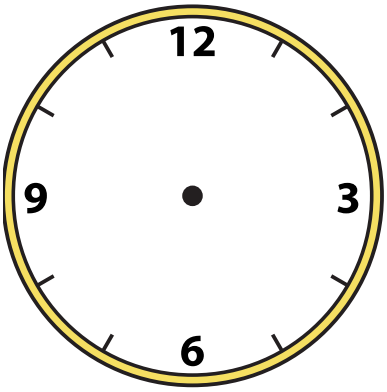

8) 8:15

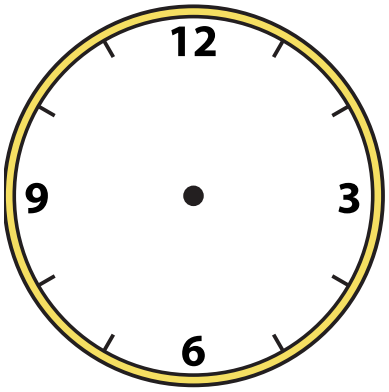

9) 4:00

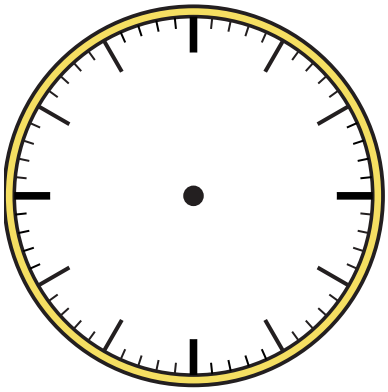

Creating Clocks

Name: **Answer Key**

Draw the hour and minute hand on the clock so it represents the time shown.

1) 7:20

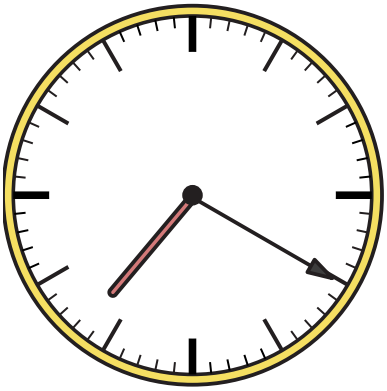

2)

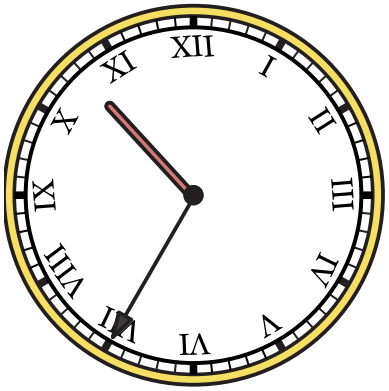

10:35

3) 5:45

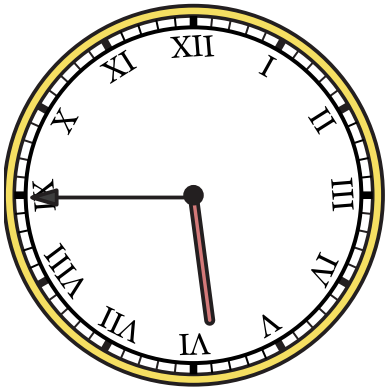

4)

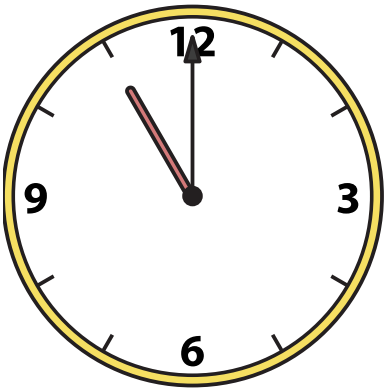

11:00

5) 5:15

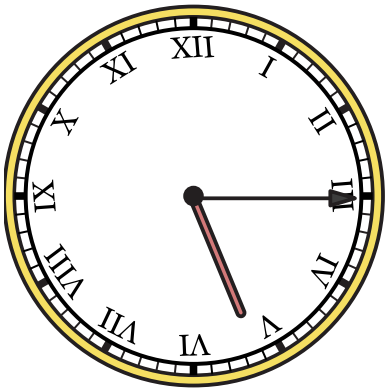

6)

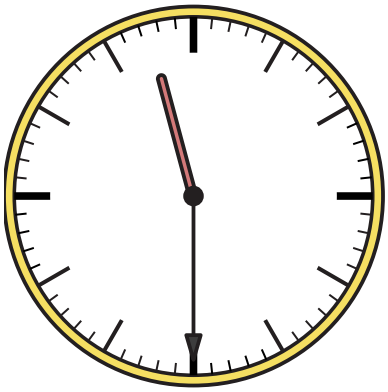

11:30

7) 7:55

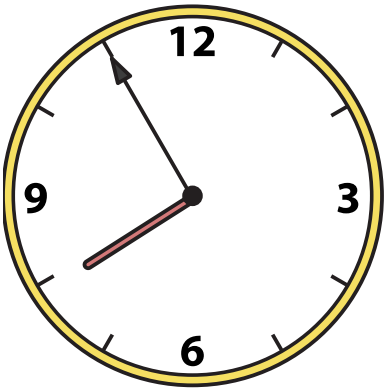

8) 8:15

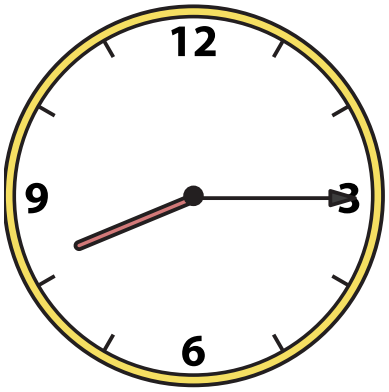

9) 4:00

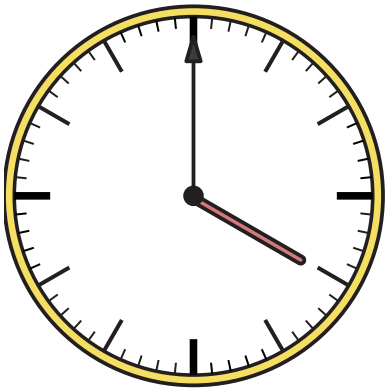